Chapter 8. Converter Transfer Functions

8.1. Review of Bode plots

- 8.1.1. Single pole response
- 8.1.2. Single zero response
- 8.1.3. Right half-plane zero
- 8.1.4. Frequency inversion
- 8.1.5. Combinations
- 8.1.6. Double pole response: resonance
- 8.1.7. The low-Q approximation
- 8.1.8. Approximate roots of an arbitrary-degree polynomial

8.2. Analysis of converter transfer functions

- 8.2.1. Example: transfer functions of the buck-boost converter
- 8.2.2. Transfer functions of some basic CCM converters
- 8.2.3. Physical origins of the right half-plane zero in converters

Converter Transfer Functions

8.3. Graphical construction of converter transfer functions

- 8.3.1. Series impedances: addition of asymptotes
- 8.3.2. Parallel impedances: inverse addition of asymptotes
- 8.3.3. Another example
- 8.3.4. Voltage divider transfer functions: division of asymptotes

8.4. Measurement of ac transfer functions and impedances

8.5. Summary of key points

The Engineering Design Process

1. *Specifications and other design goals* are defined.
2. *A circuit is proposed*. This is a creative process that draws on the physical insight and experience of the engineer.
3. *The circuit is modeled*. The converter power stage is modeled as described in Chapter 7. Components and other portions of the system are modeled as appropriate, often with vendor-supplied data.
4. *Design-oriented analysis* of the circuit is performed. This involves development of equations that allow element values to be chosen such that specifications and design goals are met. In addition, it may be necessary for the engineer to gain additional understanding and physical insight into the circuit behavior, so that the design can be improved by adding elements to the circuit or by changing circuit connections.
5. *Model verification*. Predictions of the model are compared to a laboratory prototype, under nominal operating conditions. The model is refined as necessary, so that the model predictions agree with laboratory measurements.

Design Process

6. *Worst-case analysis* (or other reliability and production yield analysis) of the circuit is performed. This involves quantitative evaluation of the model performance, to judge whether specifications are met under all conditions. Computer simulation is well-suited to this task.
7. *Iteration*. The above steps are repeated to improve the design until the worst-case behavior meets specifications, or until the reliability and production yield are acceptably high.

This Chapter: steps 4, 5, and 6

Buck-boost converter model

From Chapter 7

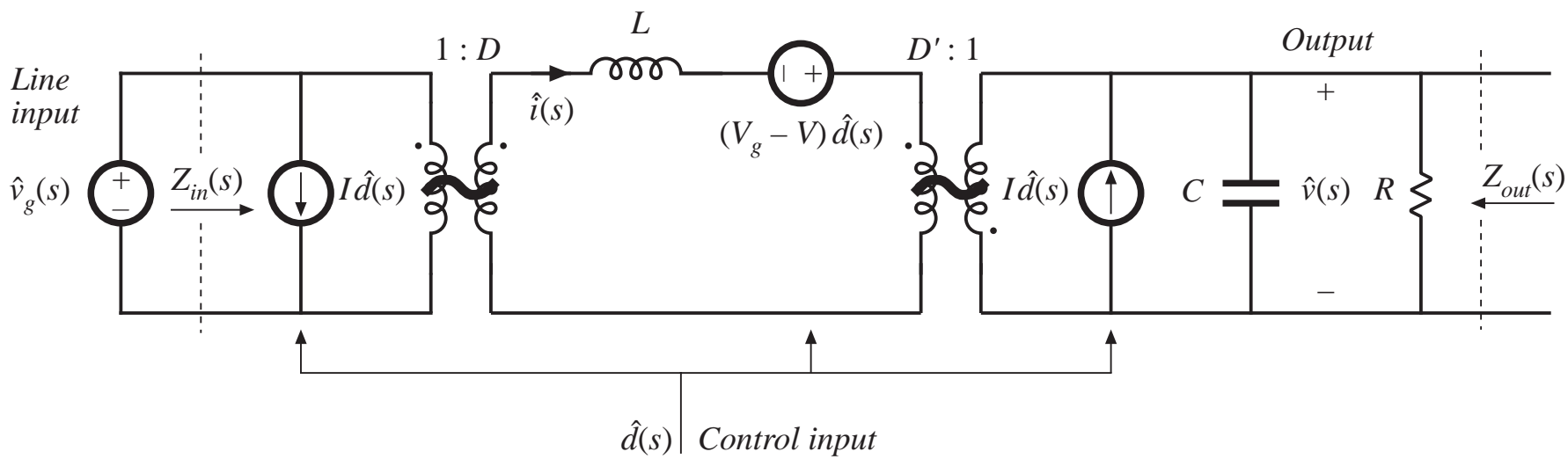

$$G_{vg}(s) = \left.\frac{\hat{v}(s)}{\hat{v}_g(s)}\right|_{\hat{d}(s)=0}$$

$$G_{vd}(s) = \left.\frac{\hat{v}(s)}{\hat{d}(s)}\right|_{\hat{v}_g(s)=0}$$

Bode plot of control-to-output transfer function

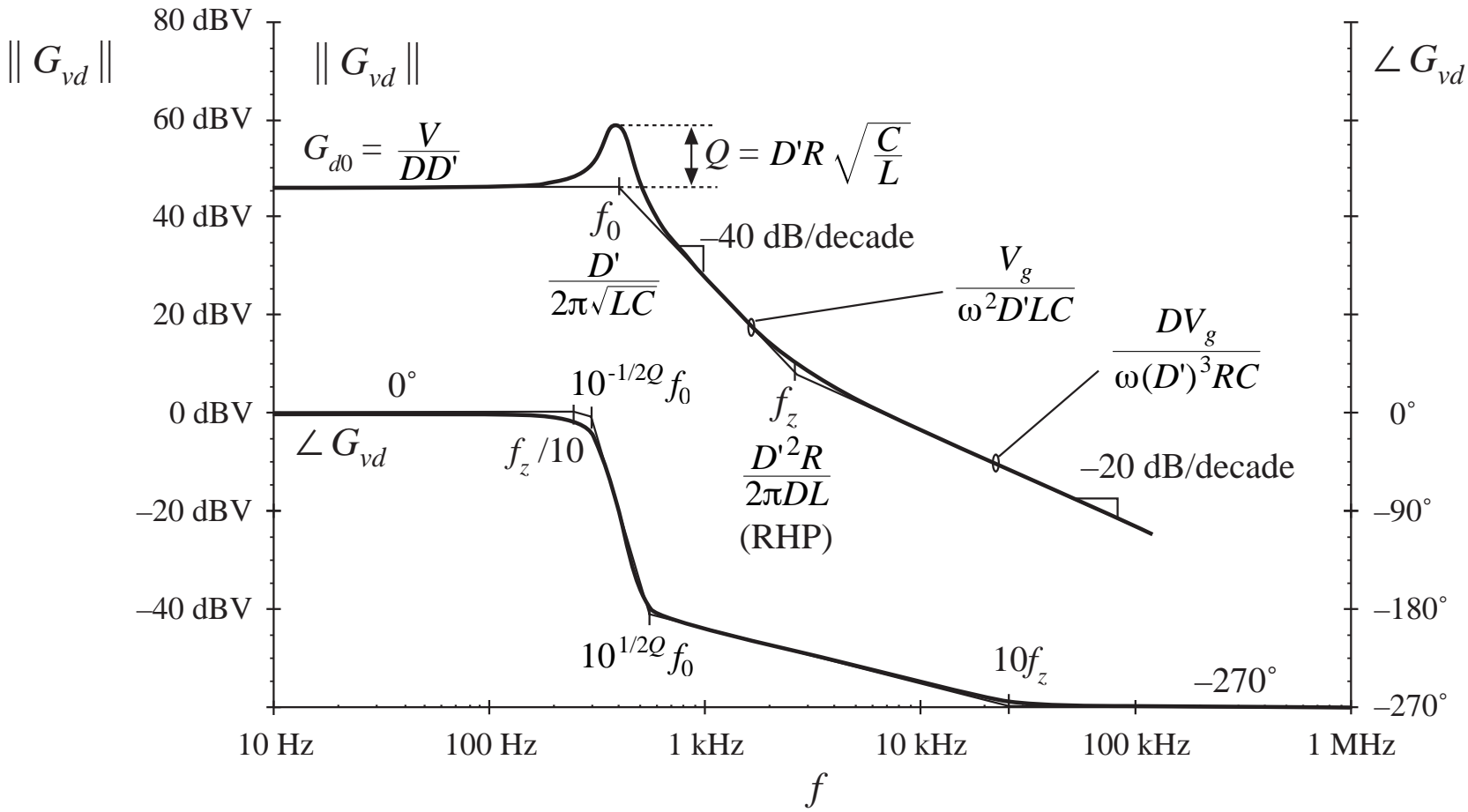

with analytical expressions for important features

Design-oriented analysis

How to approach a real (and hence, complicated) system

Problems:

- Complicated derivations
- Long equations
- Algebra mistakes

Design objectives:

- Obtain physical insight which leads engineer to synthesis of a good design
- Obtain simple equations that can be inverted, so that element values can be chosen to obtain desired behavior. Equations that cannot be inverted are useless for design!

Design-oriented analysis is a structured approach to analysis, which attempts to avoid the above problems

Some elements of design-oriented analysis, discussed in this chapter

- Writing transfer functions in normalized form, to directly expose salient features
- Obtaining simple analytical expressions for asymptotes, corner frequencies, and other salient features, allows element values to be selected such that a given desired behavior is obtained
- Use of inverted poles and zeroes, to refer transfer function gains to the most important asymptote
- Analytical approximation of roots of high-order polynomials
- Graphical construction of Bode plots of transfer functions and polynomials, to
    - avoid algebra mistakes
    - approximate transfer functions
    - obtain insight into origins of salient features

8.1. Review of Bode plots

Decibels

$$\| G \|_{\text{dB}} = 20 \log_{10}\left(\| G \| \right)$$

Decibels of quantities having units (impedance example): normalize before taking log

$$\| Z \|_{\text{dB}} = 20 \log_{10}\left(\frac{\| Z \|}{R_{base}} \right)$$

Table 8.1. Expressing magnitudes in decibels

Actual magnitude	*Magnitude in dB*
1/2	– 6dB
1	0 dB
2	6 dB
5 = 10/2	20 dB – 6 dB = 14 dB
10	20dB
$1000 = 10^3$	3 · 20dB = 60 dB

5Ω is equivalent to 14dB with respect to a base impedance of R_{base} = 1Ω, also known as 14dBΩ.

60dBμA is a current 60dB greater than a base current of 1μA, or 1mA.

Bode plot of f^n

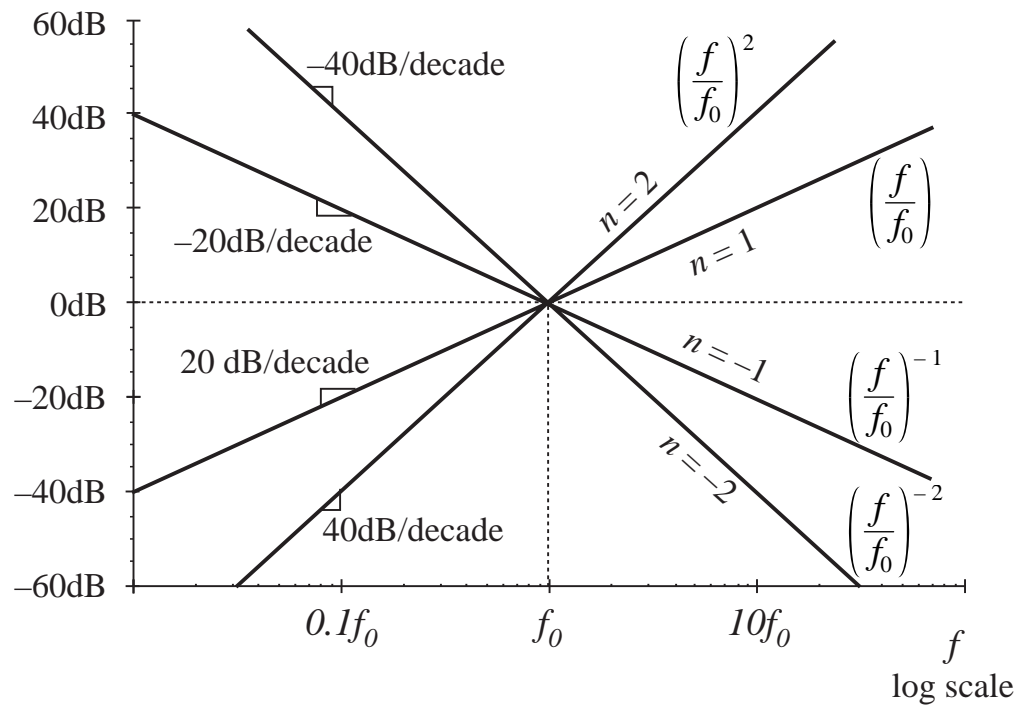

Bode plots are effectively log-log plots, which cause functions which vary as f^n to become linear plots. Given:

$$\| G \| = \left(\frac{f}{f_0} \right)^n$$

Magnitude in dB is

$$\| G \|_{\text{dB}} = 20 \log_{10} \left(\frac{f}{f_0} \right)^n = 20n \log_{10} \left(\frac{f}{f_0} \right)$$

- Slope is $20n$ dB/decade
- Magnitude is 1, or 0dB, at frequency $f = f_0$

8.1.1.

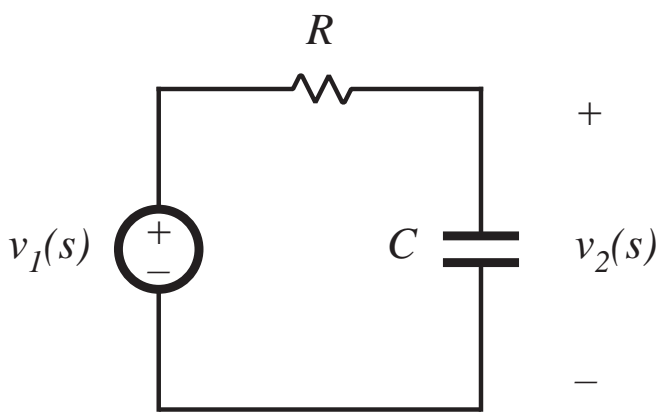

Single pole response

Simple R-C example

Transfer function is

$$G(s) = \frac{v_2(s)}{v_1(s)} = \frac{\frac{1}{sC}}{\frac{1}{sC} + R}$$

Express as rational fraction:

$$G(s) = \frac{1}{1 + sRC}$$

This coincides with the normalized form

$$G(s) = \frac{1}{\left(1 + \frac{s}{\omega_0}\right)}$$

with $\omega_0 = \frac{1}{RC}$

$G(j\omega)$ and $\| G(j\omega) \|$

Let $s = j\omega$:

$$G(j\omega) = \frac{1}{\left(1 + j\,\frac{\omega}{\omega_0}\right)} = \frac{1 - j\,\frac{\omega}{\omega_0}}{1 + \left(\frac{\omega}{\omega_0}\right)^2}$$

Magnitude is

$$\| G(j\omega) \| = \sqrt{\left[\mathrm{Re}\,(G(j\omega))\right]^2 + \left[\mathrm{Im}\,(G(j\omega))\right]^2}$$
$$= \frac{1}{\sqrt{1 + \left(\frac{\omega}{\omega_0}\right)^2}}$$

Magnitude in dB:

$$\| G(j\omega) \|_{\mathrm{dB}} = -\,20 \log_{10}\left(\sqrt{1 + \left(\frac{\omega}{\omega_0}\right)^2}\right)\ \mathrm{dB}$$

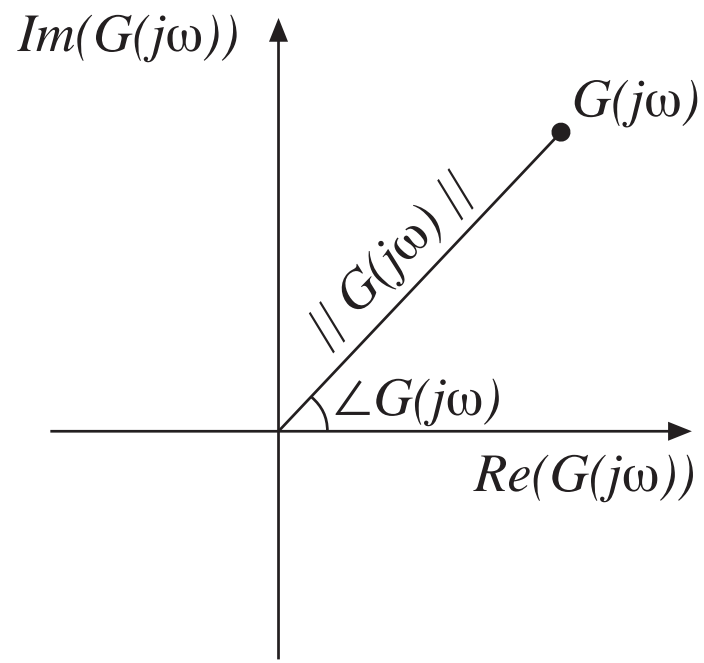

Asymptotic behavior: low frequency

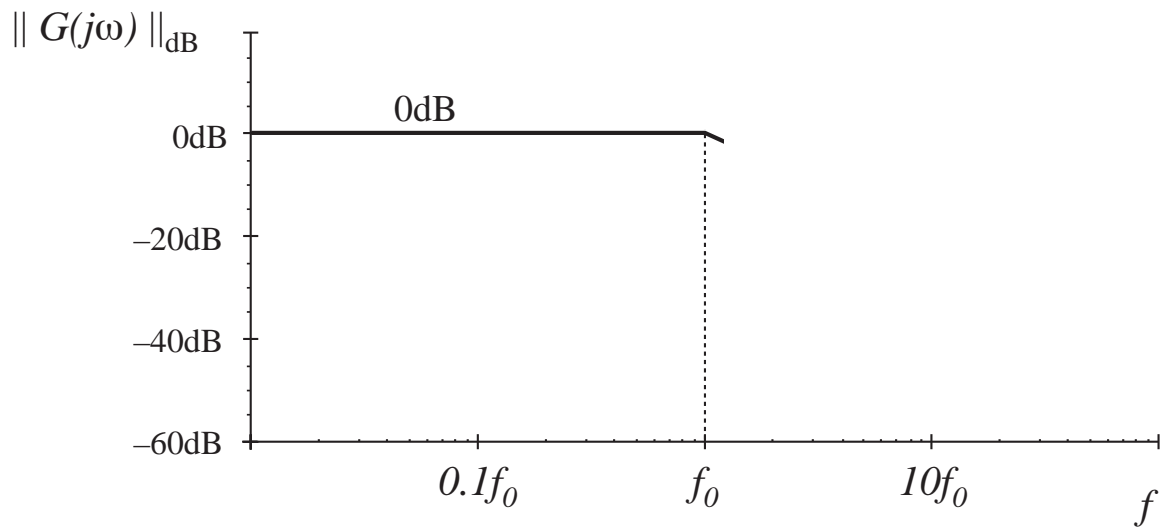

For small frequency, $\omega << \omega_0$ and $f << f_0$:

$$\left(\frac{\omega}{\omega_0}\right) << 1$$

Then $\| G(j\omega) \|$ becomes

$$\left\| G(j\omega) \right\| \approx \frac{1}{\sqrt{1}} = 1$$

Or, in dB,

$$\left\| G(j\omega) \right\|_{\text{dB}} \approx 0\text{dB}$$

This is the low-frequency asymptote of $\| G(j\omega) \|$

$$\left\| G(j\omega) \right\| = \frac{1}{\sqrt{1 + \left(\frac{\omega}{\omega_0}\right)^2}}$$

Asymptotic behavior: high frequency

For high frequency, $\omega >> \omega_0$ and $f >> f_0$:

$$\left(\frac{\omega}{\omega_0}\right) >> 1$$

$$1 + \left(\frac{\omega}{\omega_0}\right)^2 \approx \left(\frac{\omega}{\omega_0}\right)^2$$

Then $\| G(j\omega) \|$ becomes

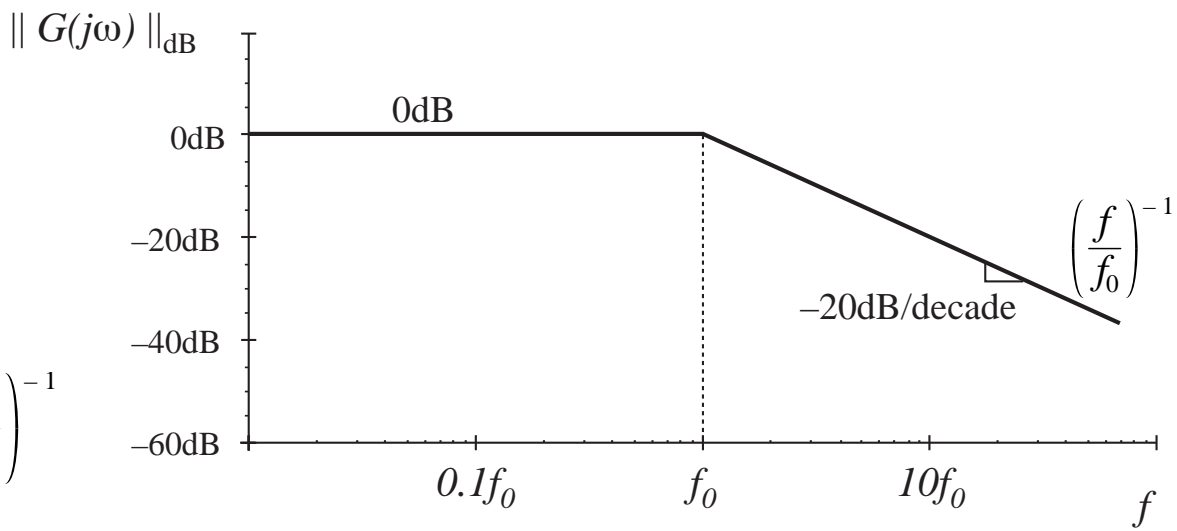

$$\| G(j\omega) \| \approx \frac{1}{\sqrt{\left(\frac{\omega}{\omega_0}\right)^2}} = \left(\frac{f}{f_0}\right)^{-1}$$

$$\| G(j\omega) \| = \frac{1}{\sqrt{1 + \left(\frac{\omega}{\omega_0}\right)^2}}$$

The high-frequency asymptote of $\| G(j\omega) \|$ varies as f^{-1}. Hence, $n = -1$, and a straight-line asymptote having a slope of -20dB/decade is obtained. The asymptote has a value of 1 at $f = f_0$.

Deviation of exact curve near $f = f_0$

Evaluate exact magnitude:

at $f = f_0$*:*

$$\left\| G(j\omega_0) \right\| = \frac{1}{\sqrt{1 + \left(\frac{\omega_0}{\omega_0}\right)^2}} = \frac{1}{\sqrt{2}}$$

$$\left\| G(j\omega_0) \right\|_{\text{dB}} = -20 \log_{10} \left(\sqrt{1 + \left(\frac{\omega_0}{\omega_0}\right)^2} \right) \approx -3 \text{ dB}$$

at $f = 0.5f_0$ *and* $2f_0$ *:*

Similar arguments show that the exact curve lies 1dB below the asymptotes.

Summary: magnitude

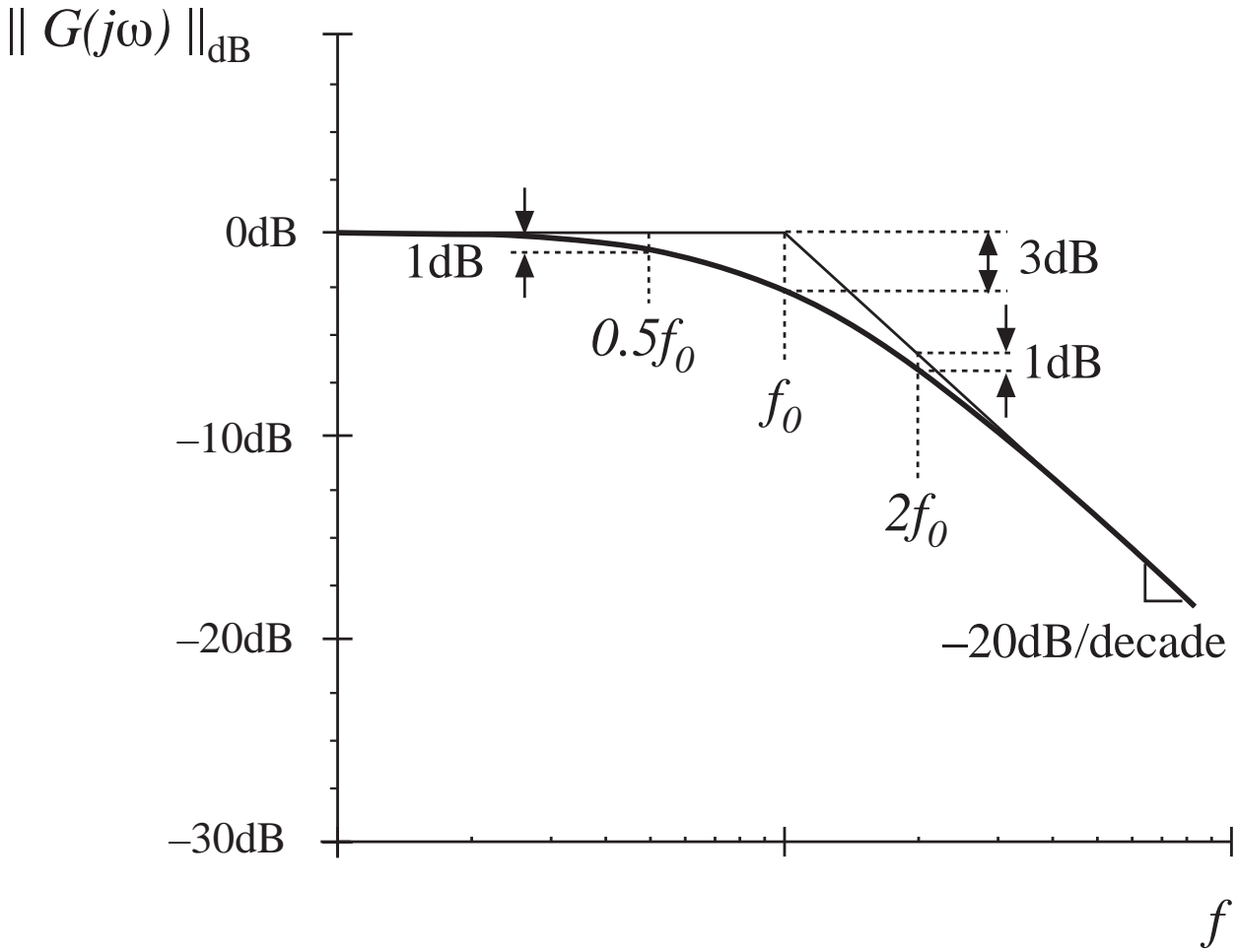

Phase of $G(j\omega)$

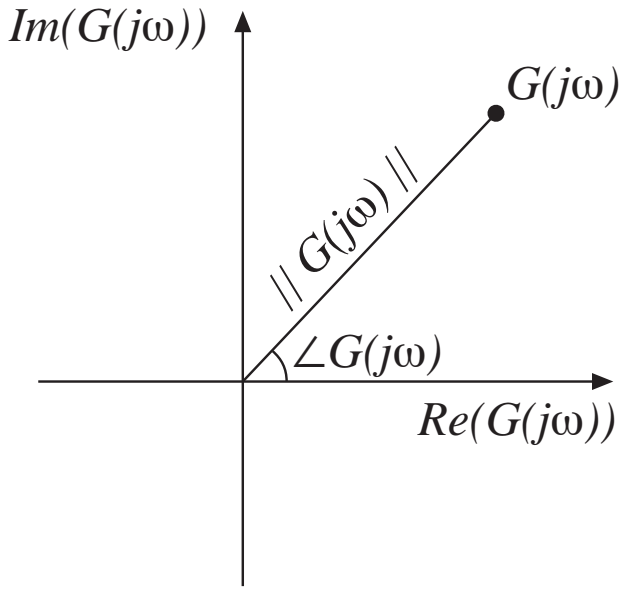

$$\angle G(j\omega) = \tan^{-1}\left(\frac{\mathrm{Im}\left(G(j\omega)\right)}{\mathrm{Re}\left(G(j\omega)\right)}\right)$$

$$G(j\omega) = \frac{1}{\left(1 + j\,\frac{\omega}{\omega_0}\right)} = \frac{1 - j\,\frac{\omega}{\omega_0}}{1 + \left(\frac{\omega}{\omega_0}\right)^2}$$

$$\angle G(j\omega) = -\tan^{-1}\left(\frac{\omega}{\omega_0}\right)$$

Phase of $G(j\omega)$

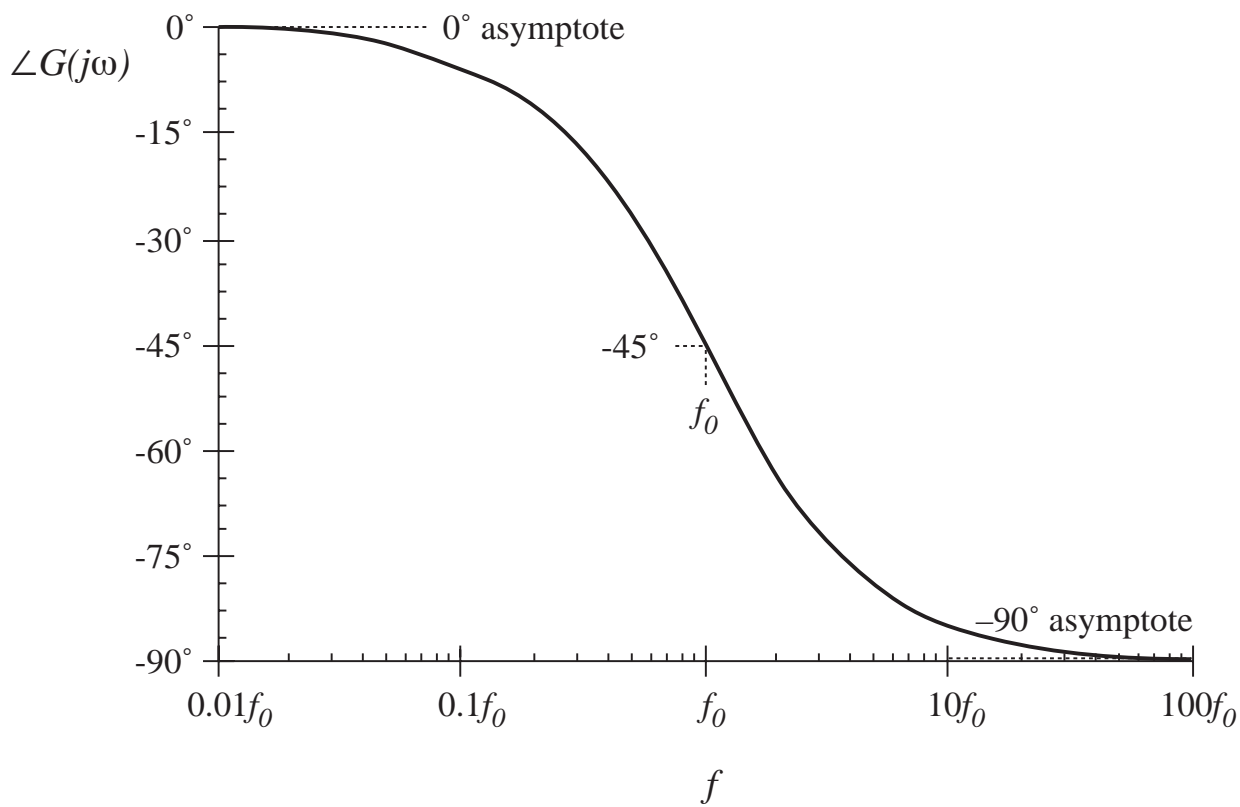

$$\angle G(j\omega) = -\tan^{-1}\left(\frac{\omega}{\omega_0}\right)$$

ω	$\angle G(j\omega)$
0	0°
ω_0	–45°
∞	–90°

Phase asymptotes

Low frequency: 0°

High frequency: –90°

Low- and high-frequency asymptotes do not intersect

Hence, need a midfrequency asymptote

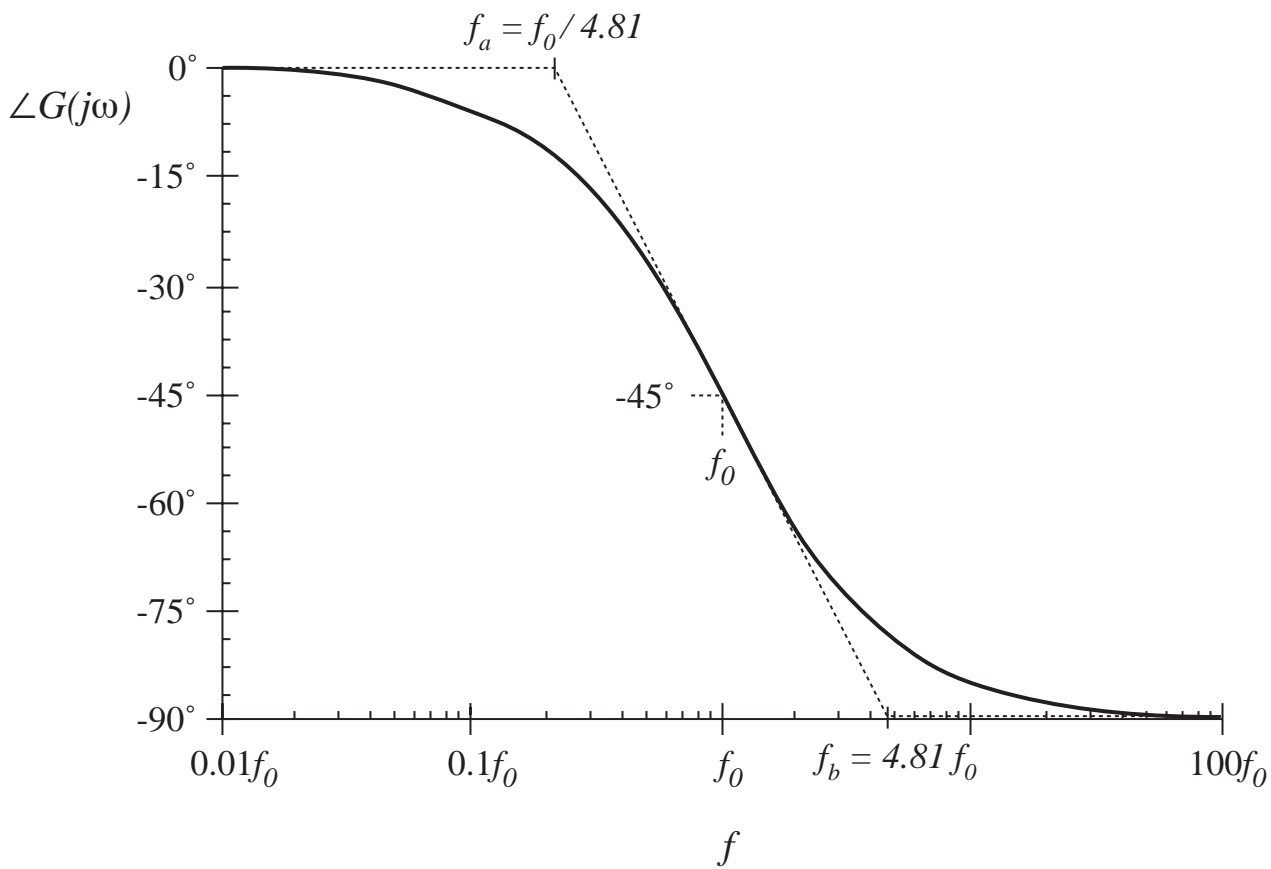

Try a midfrequency asymptote having slope identical to actual slope at the corner frequency f_0. One can show that the asymptotes then intersect at the break frequencies

$$f_a = f_0\, e^{-\pi/2} \approx f_0 / 4.81$$
$$f_b = f_0\, e^{\pi/2} \approx 4.81\, f_0$$

Phase asymptotes

$$f_a = f_0\, e^{-\pi/2} \approx f_0 / 4.81$$
$$f_b = f_0\, e^{\pi/2} \approx 4.81\, f_0$$

Phase asymptotes: a simpler choice

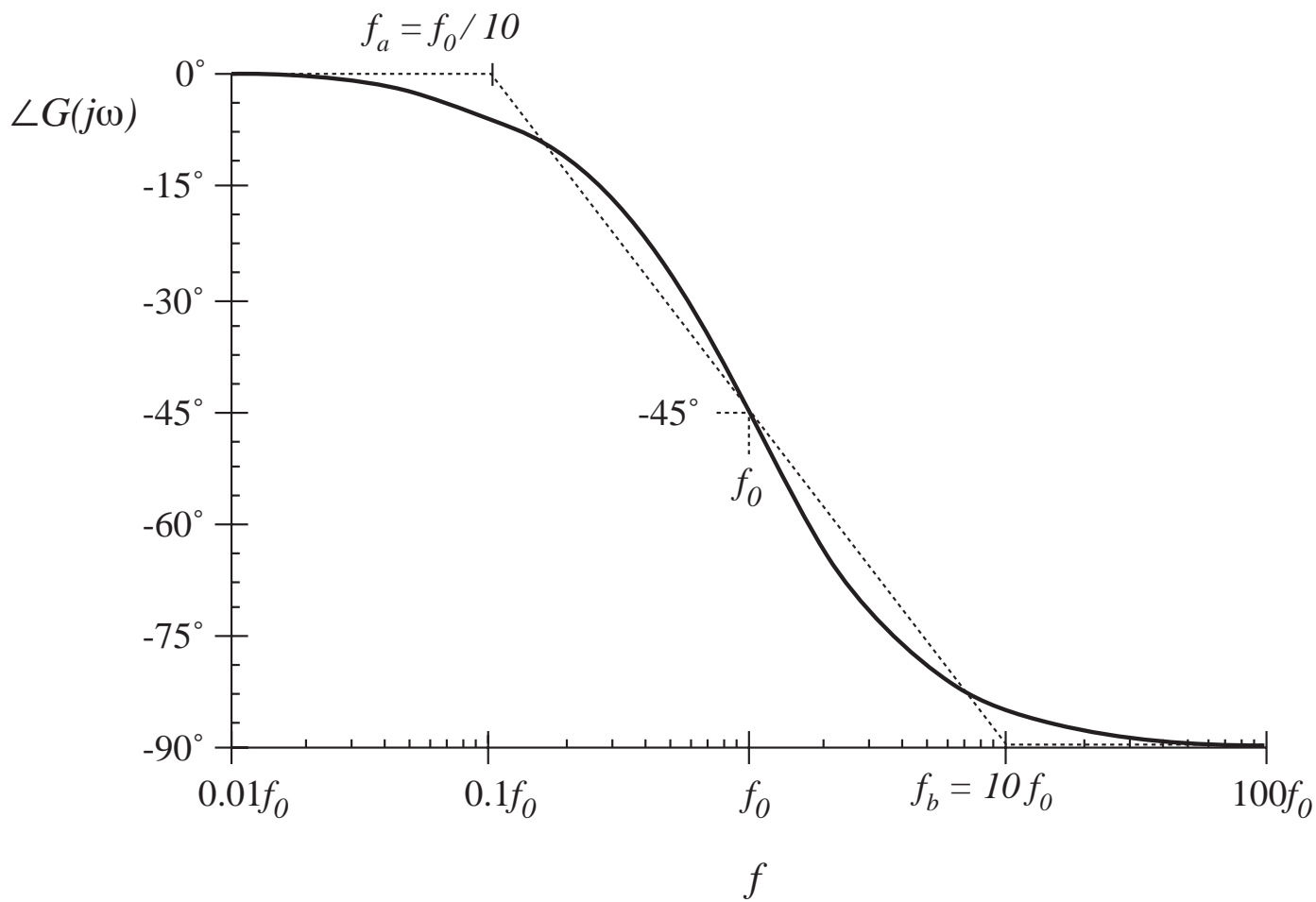

$f_a = f_0 / 10$
$f_b = 10\ f_0$

Summary: Bode plot of real pole

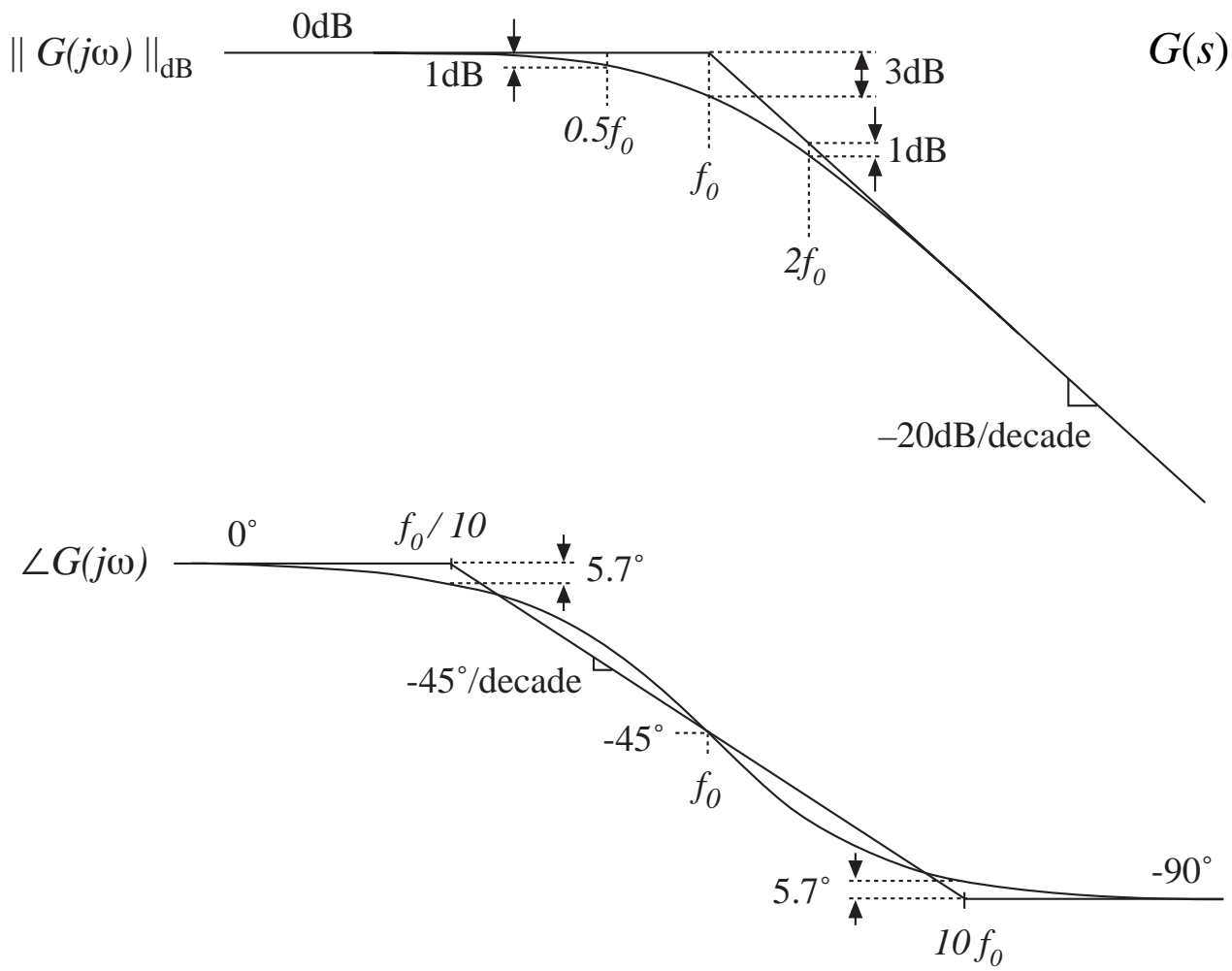

$$G(s) = \frac{1}{\left(1 + \frac{s}{\omega_0}\right)}$$

8.1.2. Single zero response

Normalized form:

$$G(s) = \left(1 + \frac{s}{\omega_0}\right)$$

Magnitude:

$$\left\| G(j\omega) \right\| = \sqrt{1 + \left(\frac{\omega}{\omega_0}\right)^2}$$

Use arguments similar to those used for the simple pole, to derive asymptotes:

0dB at low frequency, $\omega << \omega_0$

+20dB/decade slope at high frequency, $\omega >> \omega_0$

Phase:

$$\angle G(j\omega) = \tan^{-1}\left(\frac{\omega}{\omega_0}\right)$$

—with the exception of a missing minus sign, same as simple pole

Summary: Bode plot, real zero

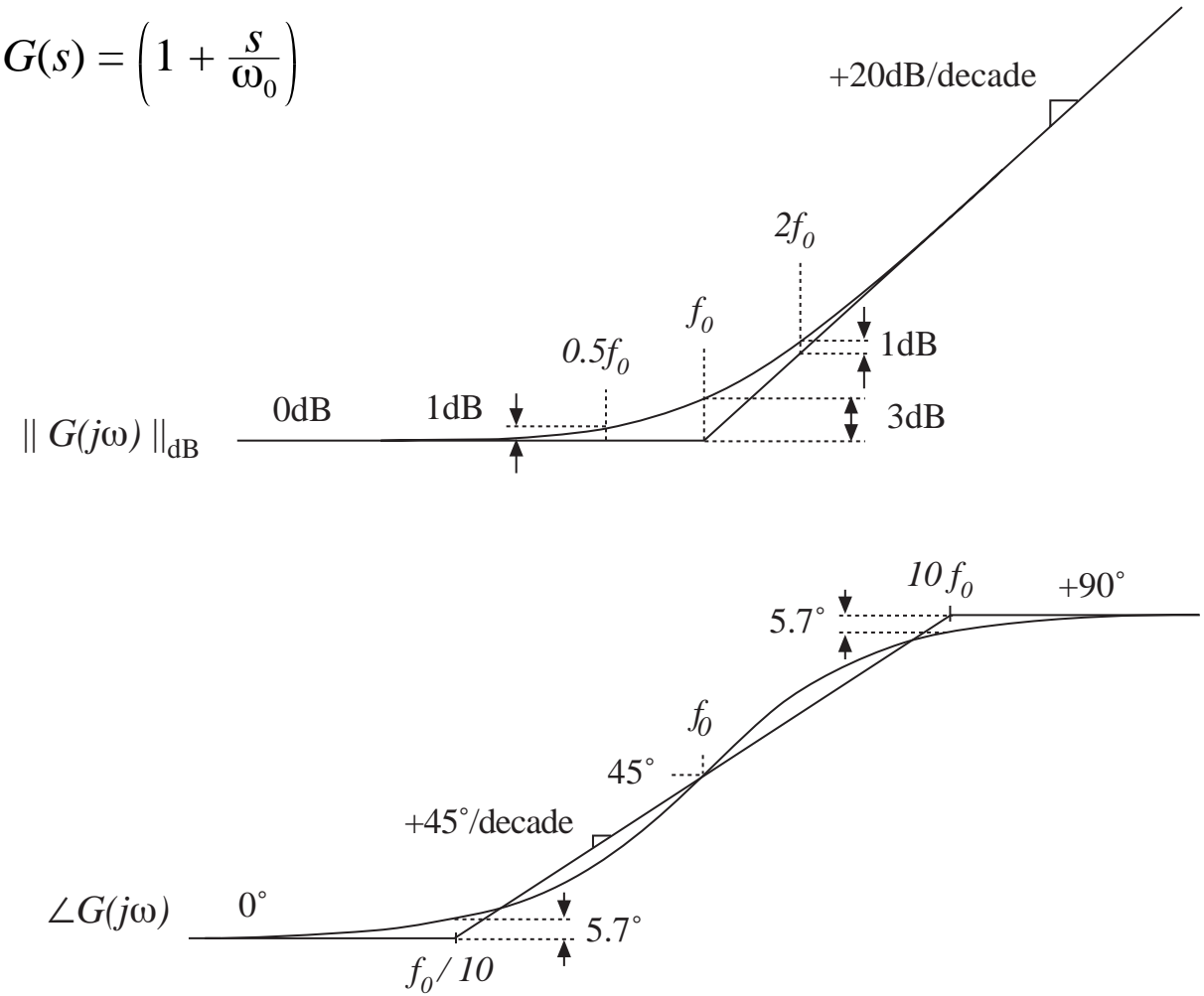

$$G(s) = \left(1 + \frac{s}{\omega_0}\right)$$

8.1.3. Right half-plane zero

Normalized form:

$$G(s) = \left(1 - \frac{s}{\omega_0}\right)$$

Magnitude:

$$\left\| G(j\omega) \right\| = \sqrt{1 + \left(\frac{\omega}{\omega_0}\right)^2}$$

—same as conventional (left half-plane) zero. Hence, magnitude asymptotes are identical to those of LHP zero.

Phase:

$$\angle G(j\omega) = -\tan^{-1}\left(\frac{\omega}{\omega_0}\right)$$

—same as real pole.

The RHP zero exhibits the magnitude asymptotes of the LHP zero, and the phase asymptotes of the pole

Summary: Bode plot, RHP zero

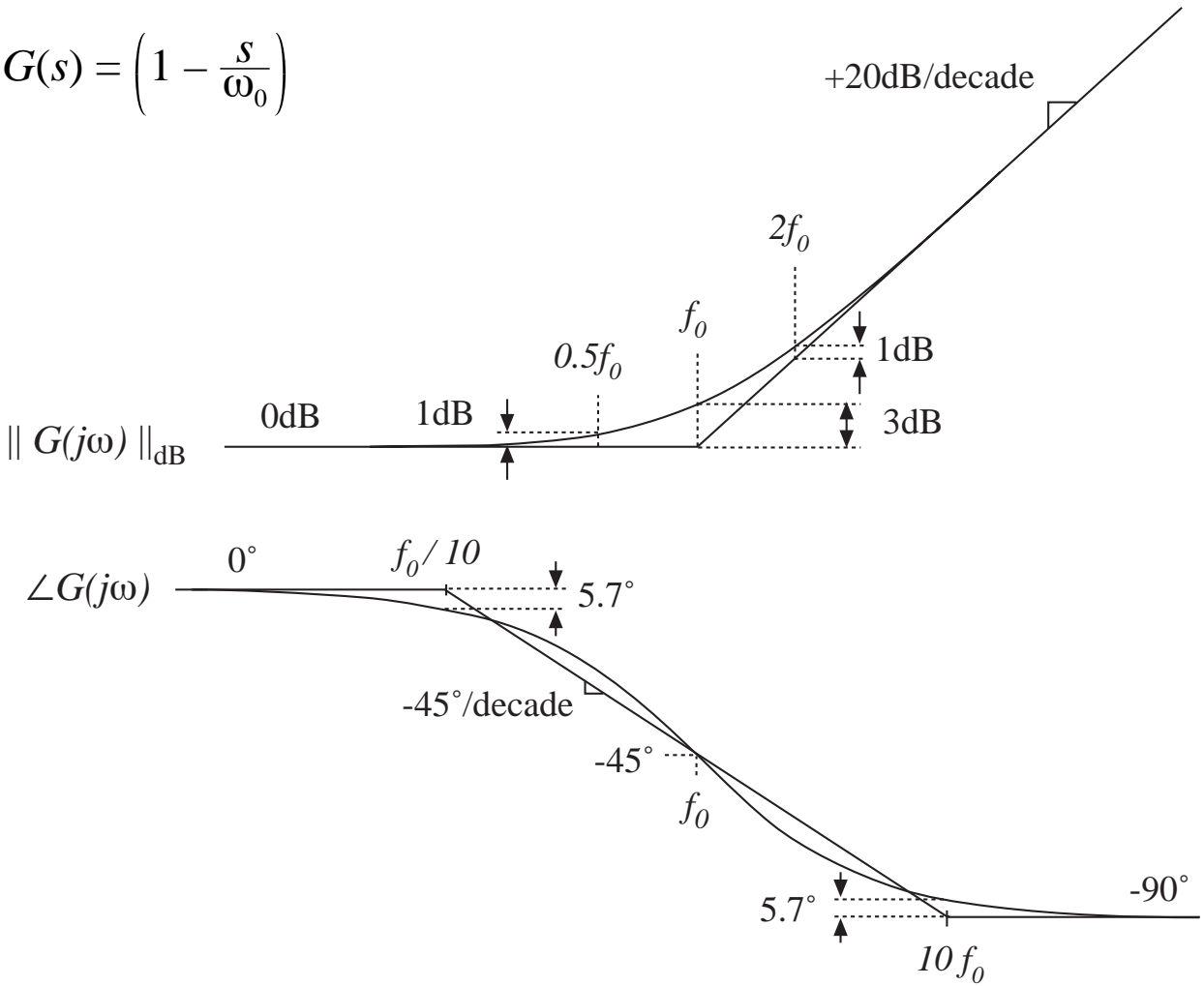

$$G(s) = \left(1 - \frac{s}{\omega_0}\right)$$

8.1.4. Frequency inversion

Reversal of frequency axis. A useful form when describing mid- or high-frequency flat asymptotes. Normalized form, inverted pole:

$$G(s) = \frac{1}{\left(1 + \frac{\omega_0}{s}\right)}$$

An algebraically equivalent form:

$$G(s) = \frac{\left(\frac{s}{\omega_0}\right)}{\left(1 + \frac{s}{\omega_0}\right)}$$

The inverted-pole format emphasizes the high-frequency gain.

Asymptotes, inverted pole

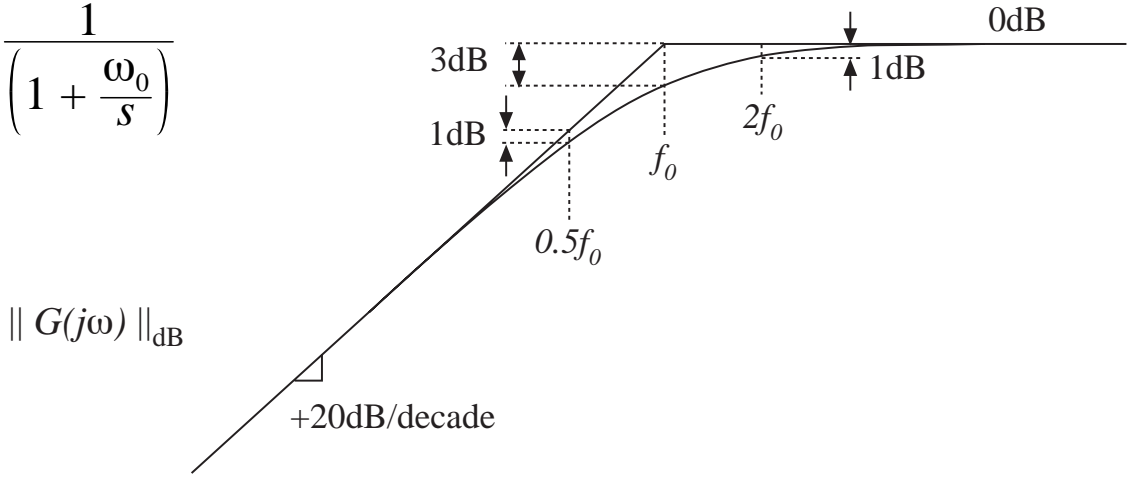

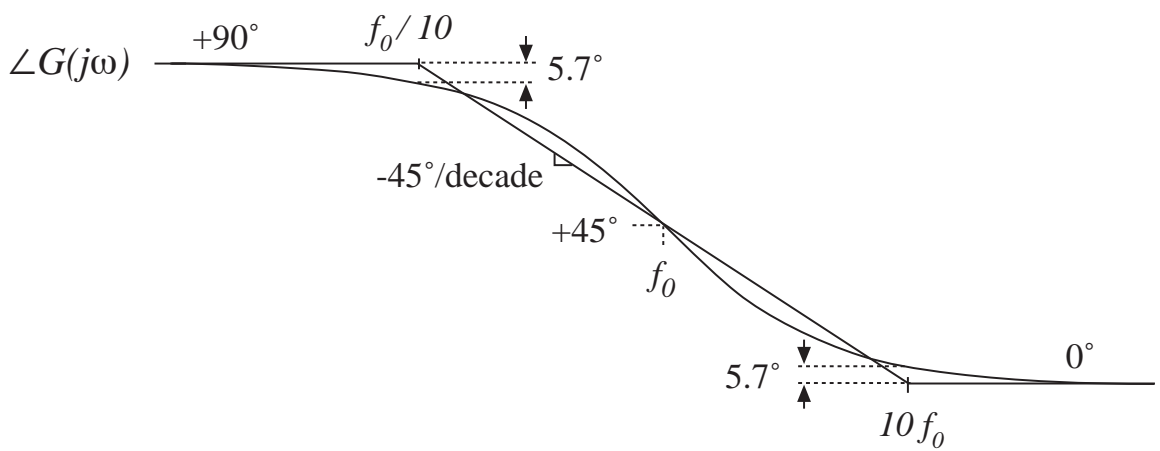

$$G(s) = \frac{1}{\left(1 + \frac{\omega_0}{s}\right)}$$

Inverted zero

Normalized form, inverted zero:

$$G(s) = \left(1 + \frac{\omega_0}{s}\right)$$

An algebraically equivalent form:

$$G(s) = \frac{\left(1 + \frac{s}{\omega_0}\right)}{\left(\frac{s}{\omega_0}\right)}$$

Again, the inverted-zero format emphasizes the high-frequency gain.

Asymptotes, inverted zero

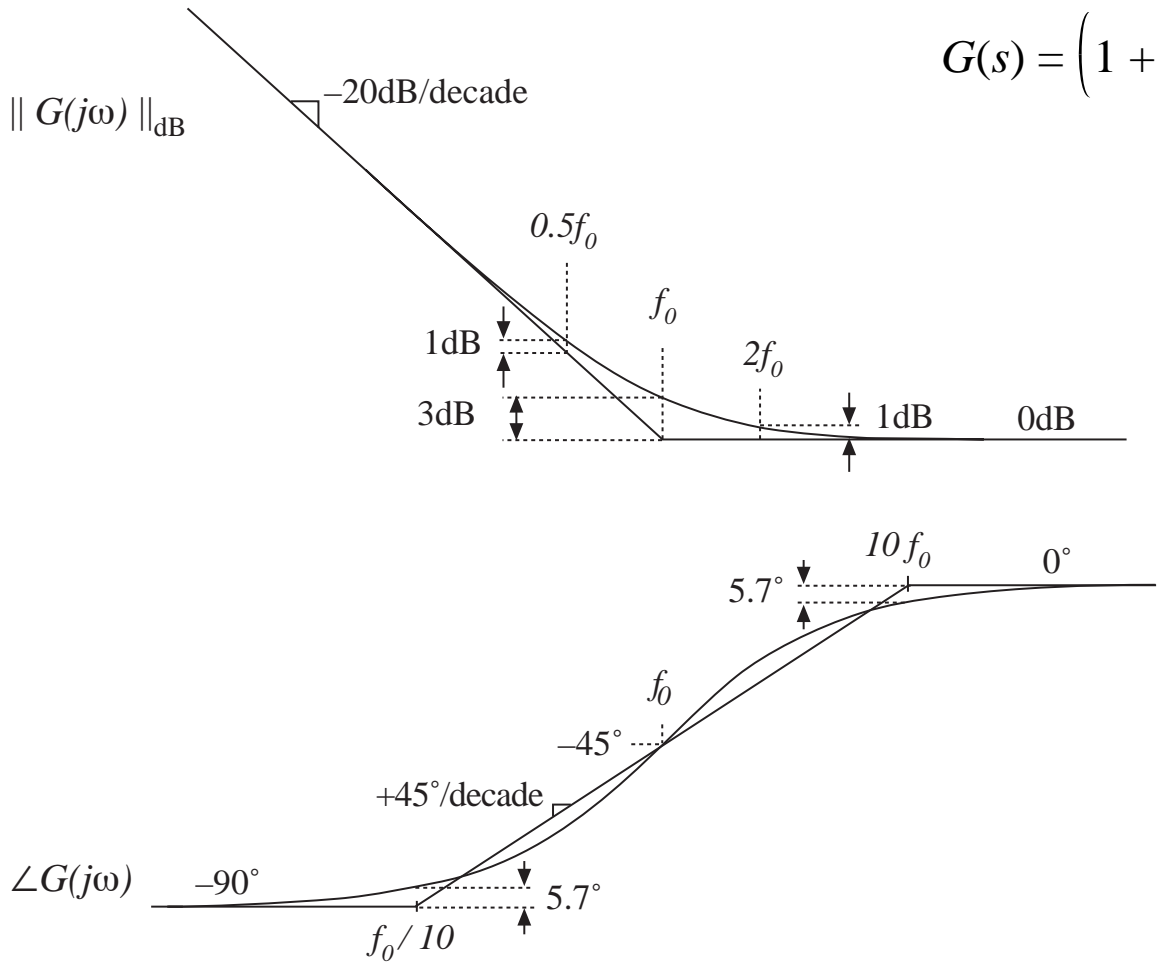

$$G(s) = \left(1 + \frac{\omega_0}{s}\right)$$

8.1.5. Combinations

Suppose that we have constructed the Bode diagrams of two complex-values functions of frequency, $G_1(\omega)$ and $G_2(\omega)$. It is desired to construct the Bode diagram of the product, $G_3(\omega) = G_1(\omega)\, G_2(\omega)$.

Express the complex-valued functions in polar form:

$$G_1(\omega) = R_1(\omega)\, e^{j\theta_1(\omega)}$$
$$G_2(\omega) = R_2(\omega)\, e^{j\theta_2(\omega)}$$
$$G_3(\omega) = R_3(\omega)\, e^{j\theta_3(\omega)}$$

The product $G_3(\omega)$ can then be written

$$G_3(\omega) = G_1(\omega)\, G_2(\omega) = R_1(\omega)\, e^{j\theta_1(\omega)}\, R_2(\omega)\, e^{j\theta_2(\omega)}$$

$$G_3(\omega) = \Big(R_1(\omega)\, R_2(\omega)\Big)\, e^{j(\theta_1(\omega) + \theta_2(\omega))}$$

Combinations

$$G_3(\omega) = \left(R_1(\omega)\, R_2(\omega) \right) e^{j(\theta_1(\omega) + \theta_2(\omega))}$$

The composite phase is

$$\theta_3(\omega) = \theta_1(\omega) + \theta_2(\omega)$$

The composite magnitude is

$$R_3(\omega) = R_1(\omega)\, R_2(\omega)$$

$$\left| R_3(\omega) \right|_{\text{dB}} = \left| R_1(\omega) \right|_{\text{dB}} + \left| R_2(\omega) \right|_{\text{dB}}$$

Composite phase is sum of individual phases.

Composite magnitude, when expressed in dB, is sum of individual magnitudes.

Example 1:

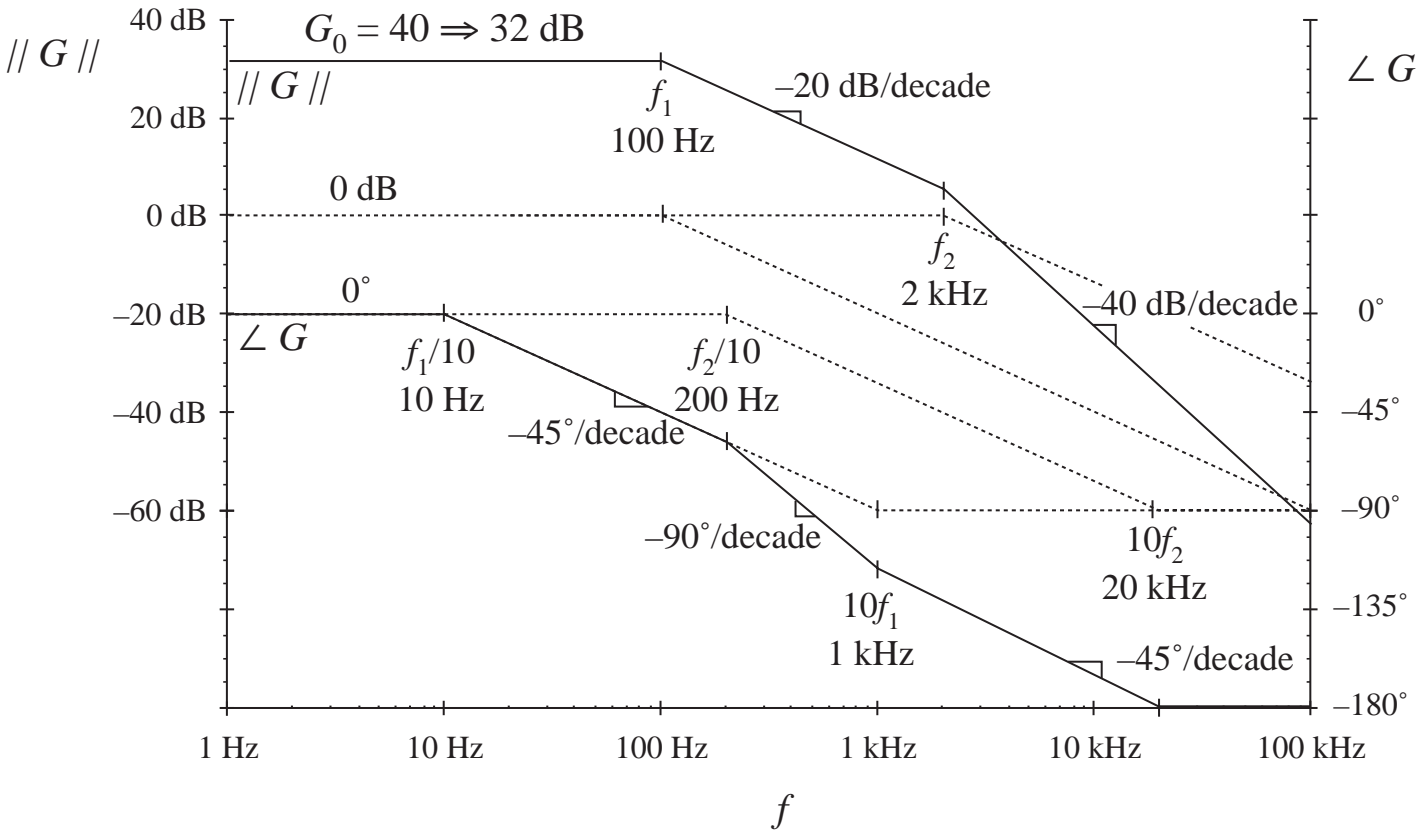

$G(s) = \dfrac{G_0}{\left(1 + \dfrac{s}{\omega_1}\right)\left(1 + \dfrac{s}{\omega_2}\right)}$

with $G_0 = 40 \Rightarrow 32$ dB, $f_1 = \omega_1/2\pi = 100$ Hz, $f_2 = \omega_2/2\pi = 2$ kHz

Example 2

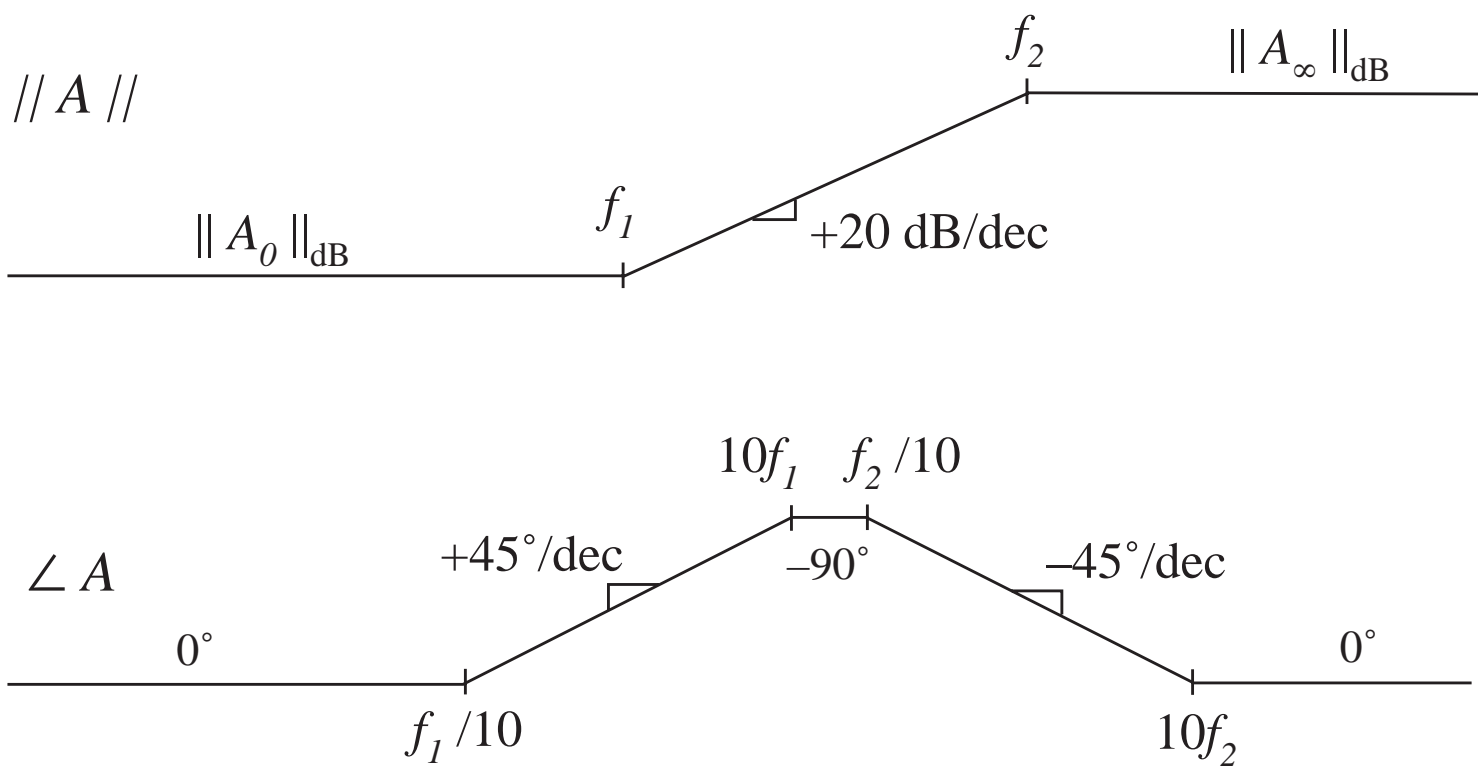

Determine the transfer function $A(s)$ corresponding to the following asymptotes:

Example 2, continued

One solution:

$$A(s) = A_0 \frac{\left(1 + \frac{s}{\omega_1}\right)}{\left(1 + \frac{s}{\omega_2}\right)}$$

Analytical expressions for asymptotes:

For $f < f_1$

$$\left\| A_0 \frac{\left(1 + \frac{s}{\omega_1}\right)}{\left(1 + \frac{s}{\omega_2}\right)} \right\|_{s = j\omega} = A_0 \frac{1}{1} = A_0$$

For $f_1 < f < f_2$

$$\left\| A_0 \frac{\left(1 + \frac{s}{\omega_1}\right)}{\left(1 + \frac{s}{\omega_2}\right)} \right\|_{s = j\omega} = A_0 \frac{\left\| \frac{s}{\omega_1} \right\|_{s = j\omega}}{1} = A_0 \frac{\omega}{\omega_1} = A_0 \frac{f}{f_1}$$

Example 2, continued

For $f > f_2$

$$\left\| A_0 \frac{\left(\cancel{1} + \frac{s}{\omega_1} \right)}{\left(\cancel{1} + \frac{s}{\omega_2} \right)} \right\|_{s = j\omega} = A_0 \frac{\left\| \frac{s}{\omega_1} \right\|_{s = j\omega}}{\left\| \frac{s}{\omega_2} \right\|_{s = j\omega}} = A_0 \frac{\omega_2}{\omega_1} = A_0 \frac{f_2}{f_1}$$

So the high-frequency asymptote is

$$A_\infty = A_0 \frac{f_2}{f_1}$$

Another way to express $A(s)$: use inverted poles and zeroes, and express $A(s)$ directly in terms of A_∞

$$A(s) = A_\infty \frac{\left(1 + \frac{\omega_1}{s} \right)}{\left(1 + \frac{\omega_2}{s} \right)}$$

8.1.6 Quadratic pole response: resonance

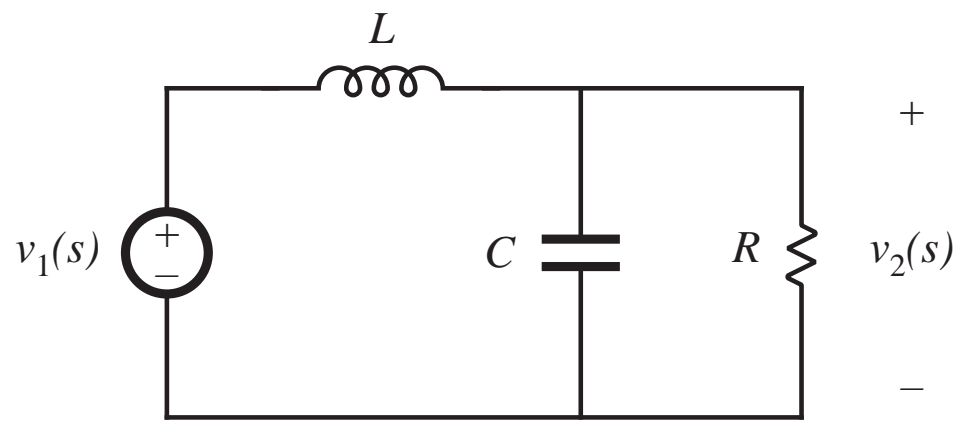

Example

$$G(s) = \frac{v_2(s)}{v_1(s)} = \frac{1}{1 + s\frac{L}{R} + s^2 LC}$$

Second-order denominator, of the form

$$G(s) = \frac{1}{1 + a_1 s + a_2 s^2}$$

with $a_1 = L/R$ and $a_2 = LC$

Two-pole low-pass filter example

How should we construct the Bode diagram?

Approach 1: factor denominator

$$G(s) = \frac{1}{1 + a_1 s + a_2 s^2}$$

We might factor the denominator using the quadratic formula, then construct Bode diagram as the combination of two real poles:

$$G(s) = \frac{1}{\left(1 - \frac{s}{s_1}\right)\left(1 - \frac{s}{s_2}\right)} \quad \text{with} \quad s_1 = -\frac{a_1}{2a_2}\left[1 - \sqrt{1 - \frac{4a_2}{a_1^2}}\right]$$

$$s_2 = -\frac{a_1}{2a_2}\left[1 + \sqrt{1 - \frac{4a_2}{a_1^2}}\right]$$

- If $4a_2 \le a_1^2$, then the roots s_1 and s_2 are real. We can construct Bode diagram as the combination of two real poles.
- If $4a_2 > a_1^2$, then the roots are complex. In Section 8.1.1, the assumption was made that ω_0 is real; hence, the results of that section cannot be applied and we need to do some additional work.

Approach 2: Define a standard normalized form for the quadratic case

$$G(s) = \frac{1}{1 + 2\zeta \frac{s}{\omega_0} + \left(\frac{s}{\omega_0}\right)^2}$$ or $$G(s) = \frac{1}{1 + \frac{s}{Q\omega_0} + \left(\frac{s}{\omega_0}\right)^2}$$

- When the coefficients of s are real and positive, then the parameters ζ, ω_0, and Q are also real and positive
- The parameters ζ, ω_0, and Q are found by equating the coefficients of s
- The parameter ω_0 is the angular corner frequency, and we can define $f_0 = \omega_0/2\pi$
- The parameter ζ is called the *damping factor.* ζ controls the shape of the exact curve in the vicinity of $f = f_0$. The roots are complex when $\zeta < 1$.
- In the alternative form, the parameter Q is called the *quality factor.* Q also controls the shape of the exact curve in the vicinity of $f = f_0$. The roots are complex when $Q > 0.5$.

The Q-factor

In a second-order system, ζ and Q are related according to

$$Q = \frac{1}{2\zeta}$$

Q is a measure of the dissipation in the system. A more general definition of Q, for sinusoidal excitation of a passive element or system is

$$Q = 2\pi \frac{\text{(peak stored energy)}}{\text{(energy dissipated per cycle)}}$$

For a second-order passive system, the two equations above are equivalent. We will see that Q has a simple interpretation in the Bode diagrams of second-order transfer functions.

Analytical expressions for f_0 and Q

Two-pole low-pass filter example: we found that

$$G(s) = \frac{v_2(s)}{v_1(s)} = \frac{1}{1 + s\frac{L}{R} + s^2 LC}$$

Equate coefficients of like powers of s with the standard form

$$G(s) = \frac{1}{1 + \frac{s}{Q\omega_0} + \left(\frac{s}{\omega_0}\right)^2}$$

Result:

$$f_0 = \frac{\omega_0}{2\pi} = \frac{1}{2\pi\sqrt{LC}}$$

$$Q = R\sqrt{\frac{C}{L}}$$

Magnitude asymptotes, quadratic form

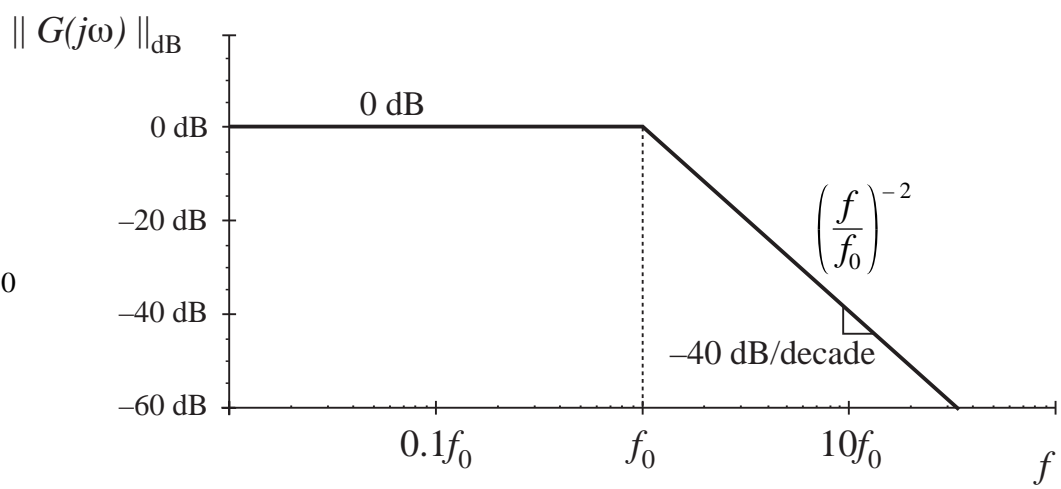

In the form $$G(s) = \frac{1}{1 + \frac{s}{Q\omega_0} + \left(\frac{s}{\omega_0}\right)^2}$$

let $s = j\omega$ and find magnitude: $$\left\| G(j\omega) \right\| = \frac{1}{\sqrt{\left(1 - \left(\frac{\omega}{\omega_0}\right)^2\right)^2 + \frac{1}{Q^2}\left(\frac{\omega}{\omega_0}\right)^2}}$$

Asymptotes are

$$\left\| G \right\| \rightarrow 1 \quad \text{for } \omega << \omega_0$$

$$\left\| G \right\| \rightarrow \left(\frac{f}{f_0}\right)^{-2} \quad \text{for } \omega >> \omega_0$$

Deviation of exact curve from magnitude asymptotes

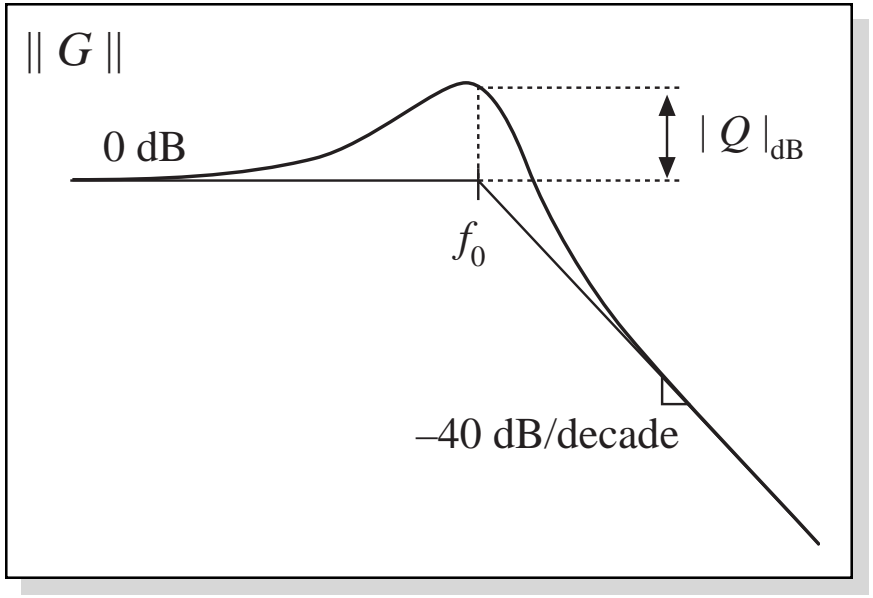

$$\left\| G(j\omega) \right\| = \frac{1}{\sqrt{\left(1 - \left(\frac{\omega}{\omega_0}\right)^2\right)^2 + \frac{1}{Q^2}\left(\frac{\omega}{\omega_0}\right)^2}}$$

At $\omega = \omega_0$, the exact magnitude is

$$\left\| G(j\omega_0) \right\| = Q \qquad \text{or, in dB:} \qquad \left\| G(j\omega_0) \right\|_{\text{dB}} = \left| Q \right|_{\text{dB}}$$

The exact curve has magnitude Q at $f = f_0$. The deviation of the exact curve from the asymptotes is $| Q |_{\text{dB}}$

Two-pole response: exact curves

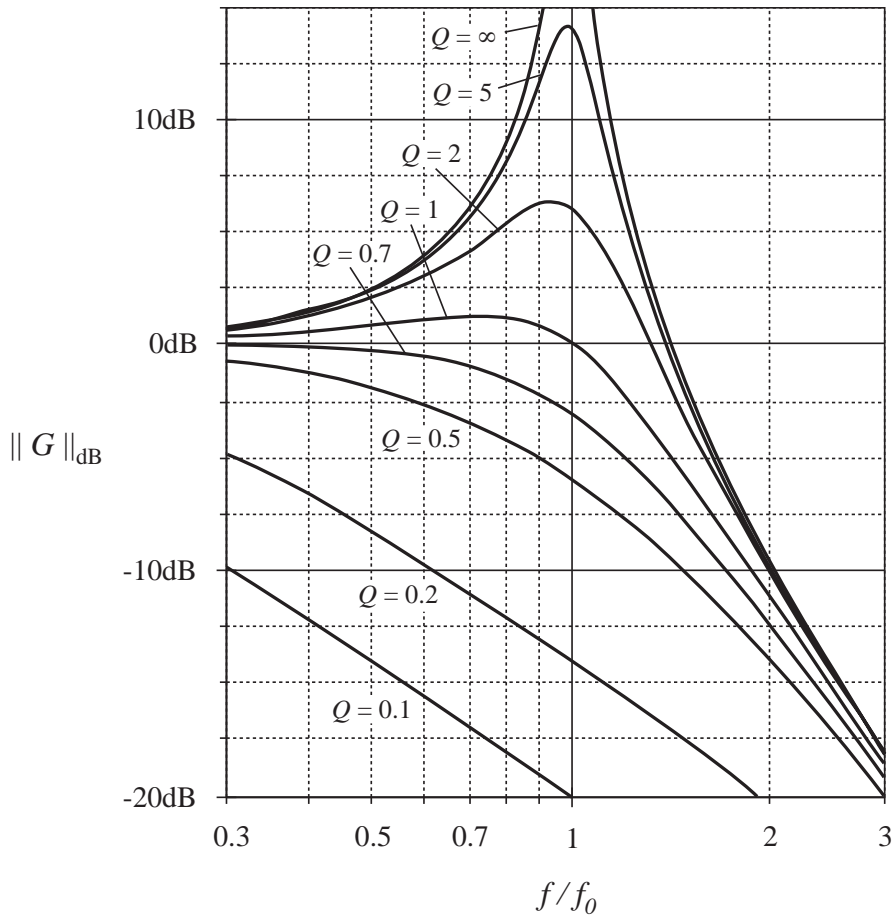

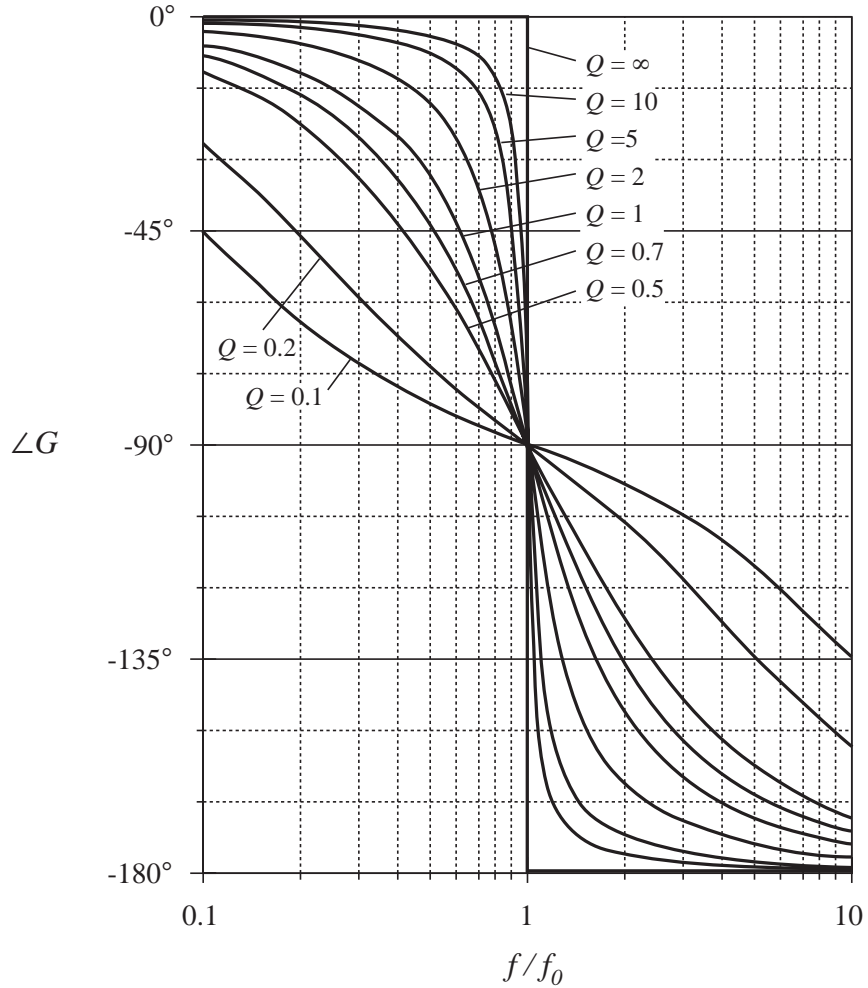

8.1.7. The low-Q approximation

Given a second-order denominator polynomial, of the form

$$G(s) = \frac{1}{1 + a_1 s + a_2 s^2} \qquad \text{or} \qquad G(s) = \frac{1}{1 + \frac{s}{Q\omega_0} + \left(\frac{s}{\omega_0}\right)^2}$$

When the roots are real, i.e., when $Q < 0.5$, then we can factor the denominator, and construct the Bode diagram using the asymptotes for real poles. We would then use the following normalized form:

$$G(s) = \frac{1}{\left(1 + \frac{s}{\omega_1}\right)\left(1 + \frac{s}{\omega_2}\right)}$$

This is a particularly desirable approach when $Q << 0.5$, i.e., when the corner frequencies ω_1 and ω_2 are well separated.

An example

A problem with this procedure is the complexity of the quadratic formula used to find the corner frequencies.

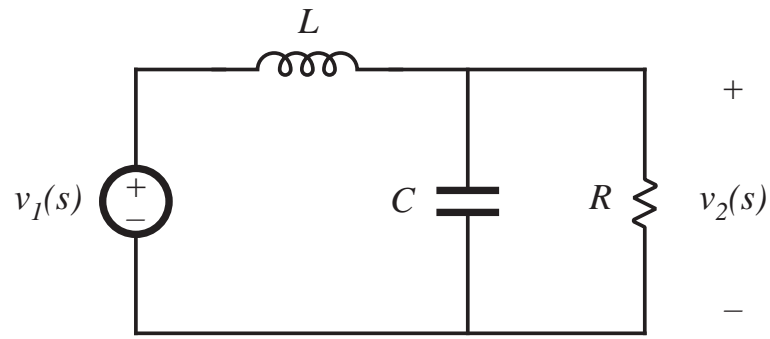

R-L-C network example:

$$G(s) = \frac{v_2(s)}{v_1(s)} = \frac{1}{1 + s\frac{L}{R} + s^2 LC}$$

Use quadratic formula to factor denominator. Corner frequencies are:

$$\omega_1, \omega_2 = \frac{L/R \pm \sqrt{\left(L/R\right)^2 - 4\,LC}}{2\,LC}$$

Factoring the denominator

$$\omega_1, \omega_2 = \frac{L/R \pm \sqrt{\left(L/R\right)^2 - 4\,LC}}{2\,LC}$$

This complicated expression yields little insight into how the corner frequencies ω_1 and ω_2 depend on R, L, and C.

When the corner frequencies are well separated in value, it can be shown that they are given by the much simpler (approximate) expressions

$$\omega_1 \approx \frac{R}{L}, \qquad \omega_2 \approx \frac{1}{RC}$$

ω_1 is then independent of C, and ω_2 is independent of L.

These simpler expressions can be derived via the Low-Q Approximation.

Derivation of the Low-Q Approximation

Given

$$G(s) = \frac{1}{1 + \frac{s}{Q\omega_0} + \left(\frac{s}{\omega_0}\right)^2}$$

Use quadratic formula to express corner frequencies ω_1 and ω_2 in terms of Q and ω_0 as:

$$\omega_1 = \frac{\omega_0}{Q} \frac{1 - \sqrt{1 - 4Q^2}}{2} \qquad \omega_2 = \frac{\omega_0}{Q} \frac{1 + \sqrt{1 - 4Q^2}}{2}$$

Corner frequency ω_2

$$\omega_2 = \frac{\omega_0}{Q} \frac{1 + \sqrt{1 - 4Q^2}}{2}$$

can be written in the form

$$\omega_2 = \frac{\omega_0}{Q} F(Q)$$

where

$$F(Q) = \frac{1}{2}\left(1 + \sqrt{1 - 4Q^2}\right)$$

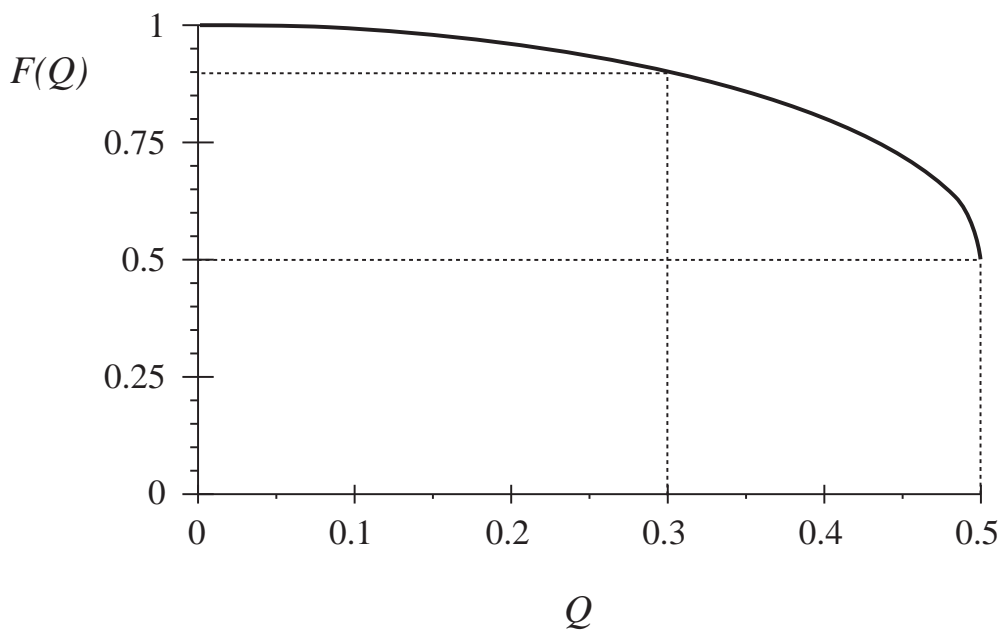

For small Q, $F(Q)$ tends to 1. We then obtain

$$\omega_2 \approx \frac{\omega_0}{Q} \quad \text{for } Q << \frac{1}{2}$$

For $Q < 0.3$, the approximation $F(Q) = 1$ is within 10% of the exact value.

Corner frequency ω_1

$$\omega_1 = \frac{\omega_0}{Q} \frac{1 - \sqrt{1 - 4Q^2}}{2}$$

can be written in the form

$$\omega_1 = \frac{Q\,\omega_0}{F(Q)}$$

where

$$F(Q) = \frac{1}{2}\left(1 + \sqrt{1 - 4Q^2}\right)$$

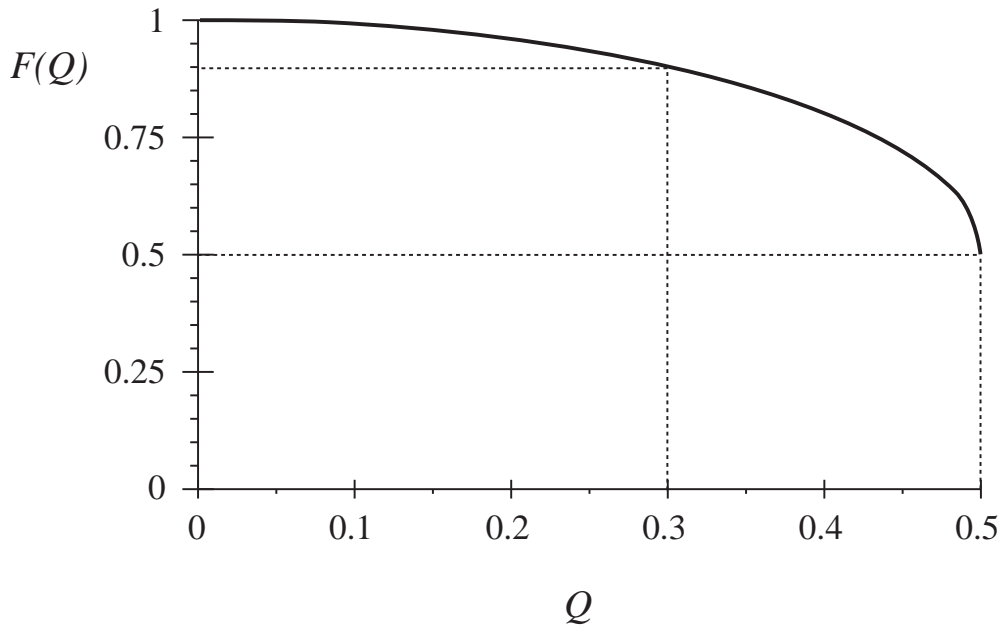

For small Q, $F(Q)$ tends to 1.
We then obtain

$$\omega_1 \approx Q\,\omega_0 \quad \text{for } Q << \frac{1}{2}$$

For Q < 0.3, the approximation $F(Q)$ = 1 is within 10% of the exact value.

The Low-Q Approximation

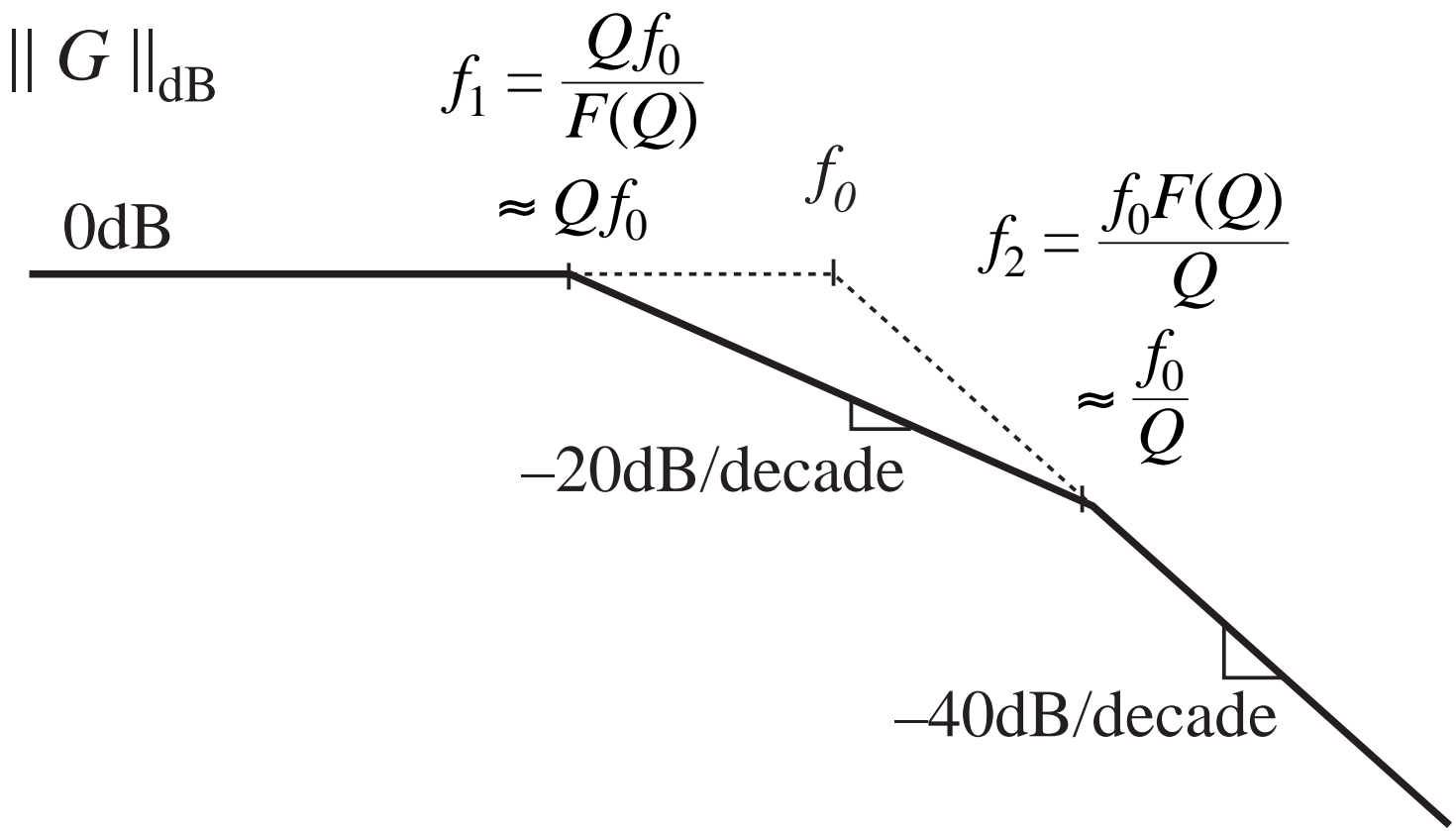

R-L-C Example

For the previous example:

$$G(s) = \frac{v_2(s)}{v_1(s)} = \frac{1}{1 + s\frac{L}{R} + s^2 LC}$$

$$f_0 = \frac{\omega_0}{2\pi} = \frac{1}{2\pi\sqrt{LC}}$$

$$Q = R\sqrt{\frac{C}{L}}$$

Use of the Low-Q Approximation leads to

$$\omega_1 \approx Q\,\omega_0 = R\sqrt{\frac{C}{L}}\,\frac{1}{\sqrt{LC}} = \frac{R}{L}$$

$$\omega_2 \approx \frac{\omega_0}{Q} = \frac{1}{\sqrt{LC}}\,\frac{1}{R\sqrt{\frac{C}{L}}} = \frac{1}{RC}$$

8.1.8. Approximate Roots of an Arbitrary-Degree Polynomial

Generalize the low-Q approximation to obtain approximate factorization of the nth-order polynomial

$$P(s) = 1 + a_1 s + a_2 s^2 + \cdots + a_n s^n$$

It is desired to factor this polynomial in the form

$$P(s) = \left(1 + \tau_1 s\right)\left(1 + \tau_2 s\right) \cdots \left(1 + \tau_n s\right)$$

When the roots are real and well separated in value, then approximate analytical expressions for the time constants τ_1, τ_2, ... τ_n can be found, that typically are simple functions of the circuit element values.

Objective: find a general method for deriving such expressions. Include the case of complex root pairs.

Derivation of method

Multiply out factored form of polynomial, then equate to original form (equate like powers of s):

$$
\begin{aligned}
a_1 &= \tau_1 + \tau_2 + \cdots + \tau_n \\
a_2 &= \tau_1\left(\tau_2 + \cdots + \tau_n\right) + \tau_2\left(\tau_3 + \cdots + \tau_n\right) + \cdots \\
a_3 &= \tau_1\tau_2\left(\tau_3 + \cdots + \tau_n\right) + \tau_2\tau_3\left(\tau_4 + \cdots + \tau_n\right) + \cdots \\
&\vdots \\
a_n &= \tau_1\tau_2\tau_3\cdots\tau_n
\end{aligned}
$$

- Exact system of equations relating roots to original coefficients
- Exact general solution is hopeless
- Under what conditions can solution for time constants be easily approximated?

Approximation of time constants

when roots are real and well separated

System of equations:

(from previous slide)

$$a_1 = \tau_1 + \tau_2 + \cdots + \tau_n$$

$$a_2 = \tau_1\left(\tau_2 + \cdots + \tau_n\right) + \tau_2\left(\tau_3 + \cdots + \tau_n\right) + \cdots$$

$$a_3 = \tau_1\tau_2\left(\tau_3 + \cdots + \tau_n\right) + \tau_2\tau_3\left(\tau_4 + \cdots + \tau_n\right) + \cdots$$

$$\vdots$$

$$a_n = \tau_1\tau_2\tau_3\cdots\tau_n$$

Suppose that roots are real and well-separated, and are arranged in decreasing order of magnitude:

$$\left|\tau_1\right| >> \left|\tau_2\right| >> \cdots >> \left|\tau_n\right|$$

Then the first term of each equation is dominant

$\Rightarrow$ Neglect second and following terms in each equation above

Approximation of time constants

when roots are real and well separated

System of equations:

(only first term in each equation is included)

$$a_1 \approx \tau_1$$
$$a_2 \approx \tau_1 \tau_2$$
$$a_3 \approx \tau_1 \tau_2 \tau_3$$
$$\vdots$$
$$a_n = \tau_1 \tau_2 \tau_3 \cdots \tau_n$$

Solve for the time constants:

$$\tau_1 \approx a_1$$

$$\tau_2 \approx \frac{a_2}{a_1}$$

$$\tau_3 \approx \frac{a_3}{a_2}$$

$$\vdots$$

$$\tau_n \approx \frac{a_n}{a_{n-1}}$$

Result

when roots are real and well separated

If the following inequalities are satisfied

$$\left| a_1 \right| >> \left| \frac{a_2}{a_1} \right| >> \left| \frac{a_3}{a_2} \right| >> \cdots >> \left| \frac{a_n}{a_{n-1}} \right|$$

Then the polynomial $P(s)$ has the following approximate factorization

$$P(s) \approx \left(1 + a_1 s\right) \left(1 + \frac{a_2}{a_1} s\right) \left(1 + \frac{a_3}{a_2} s\right) \cdots \left(1 + \frac{a_n}{a_{n-1}} s\right)$$

- If the a_n coefficients are simple analytical functions of the element values L, C, etc., then the roots are similar simple analytical functions of L, C, etc.
- Numerical values are used to justify the approximation, but analytical expressions for the roots are obtained

When two roots are not well separated

then leave their terms in quadratic form

Suppose inequality k is not satisfied:

$$\left| a_1 \right| >> \left| \frac{a_2}{a_1} \right| >> \cdots >> \left| \frac{a_k}{a_{k-1}} \right| \quad \not>> \quad \left| \frac{a_{k+1}}{a_k} \right| >> \cdots >> \left| \frac{a_n}{a_{n-1}} \right|$$

$\uparrow$

not satisfied

Then leave the terms corresponding to roots k and $(k+1)$ in quadratic form, as follows:

$$P(s) \approx \left(1 + a_1 s\right) \left(1 + \frac{a_2}{a_1} s\right) \cdots \left(1 + \frac{a_k}{a_{k-1}} s + \frac{a_{k+1}}{a_{k-1}} s^2\right) \cdots \left(1 + \frac{a_n}{a_{n-1}} s\right)$$

This approximation is accurate provided

$$\left| a_1 \right| >> \left| \frac{a_2}{a_1} \right| >> \cdots >> \left| \frac{a_k}{a_{k-1}} \right| >> \left| \frac{a_{k-2}\, a_{k+1}}{a_{k-1}^2} \right| >> \left| \frac{a_{k+2}}{a_{k+1}} \right| >> \cdots >> \left| \frac{a_n}{a_{n-1}} \right|$$

When the first inequality is violated

A special case for quadratic roots

When inequality 1 is not satisfied:

$$\left| a_1 \right| \quad \not\gg \quad \left| \frac{a_2}{a_1} \right| >> \left| \frac{a_3}{a_2} \right| >> \cdots >> \left| \frac{a_n}{a_{n-1}} \right|$$

↑
not
satisfied

Then leave the first two roots in quadratic form, as follows:

$$P(s) \approx \left(1 + a_1 s + a_2 s^2\right)\left(1 + \frac{a_3}{a_2} s\right) \cdots \left(1 + \frac{a_n}{a_{n-1}} s\right)$$

This approximation is justified provided

$$\left| \frac{a_2^2}{a_3} \right| >> \left| a_1 \right| >> \left| \frac{a_3}{a_2} \right| >> \left| \frac{a_4}{a_3} \right| >> \cdots >> \left| \frac{a_n}{a_{n-1}} \right|$$

Other cases

- When several isolated inequalities are violated
  - Leave the corresponding roots in quadratic form
  - See next two slides

- When several adjacent inequalities are violated
  - Then the corresponding roots are close in value
  - Must use cubic or higher-order roots

Leaving adjacent roots in quadratic form

In the case when inequality *k* is not satisfied:

$$\left| a_1 \right| \gg \left| \frac{a_2}{a_1} \right| \gg \cdots \gg \left| \frac{a_k}{a_{k-1}} \right| \not\gg \left| \frac{a_{k+1}}{a_k} \right| \gg \cdots \gg \left| \frac{a_n}{a_{n-1}} \right|$$

Then leave the corresponding roots in quadratic form:

$$P(s) \approx \left(1 + a_1 s\right) \left(1 + \frac{a_2}{a_1} s\right) \cdots \left(1 + \frac{a_k}{a_{k-1}} s + \frac{a_{k+1}}{a_{k-1}} s^2\right) \cdots \left(1 + \frac{a_n}{a_{n-1}} s\right)$$

This approximation is accurate provided that

$$\left| a_1 \right| \gg \left| \frac{a_2}{a_1} \right| \gg \cdots \gg \left| \frac{a_k}{a_{k-1}} \right| \gg \left| \frac{a_{k-2}\, a_{k+1}}{a_{k-1}^2} \right| \gg \left| \frac{a_{k+2}}{a_{k+1}} \right| \gg \cdots \gg \left| \frac{a_n}{a_{n-1}} \right|$$

(derivation is similar to the case of well-separated roots)

When the first inequality is not satisfied

The formulas of the previous slide require a special form for the case when the first inequality is not satisfied:

$$\left| a_1 \right| \not\gg \left| \frac{a_2}{a_1} \right| \gg \left| \frac{a_3}{a_2} \right| \gg \cdots \gg \left| \frac{a_n}{a_{n-1}} \right|$$

We should then use the following form:

$$P(s) \approx \left(1 + a_1 s + a_2 s^2 \right) \left(1 + \frac{a_3}{a_2} s \right) \cdots \left(1 + \frac{a_n}{a_{n-1}} s \right)$$

The conditions for validity of this approximation are:

$$\left| \frac{a_2^2}{a_3} \right| \gg \left| a_1 \right| \gg \left| \frac{a_3}{a_2} \right| \gg \left| \frac{a_4}{a_3} \right| \gg \cdots \gg \left| \frac{a_n}{a_{n-1}} \right|$$

Example
Damped input EMI filter

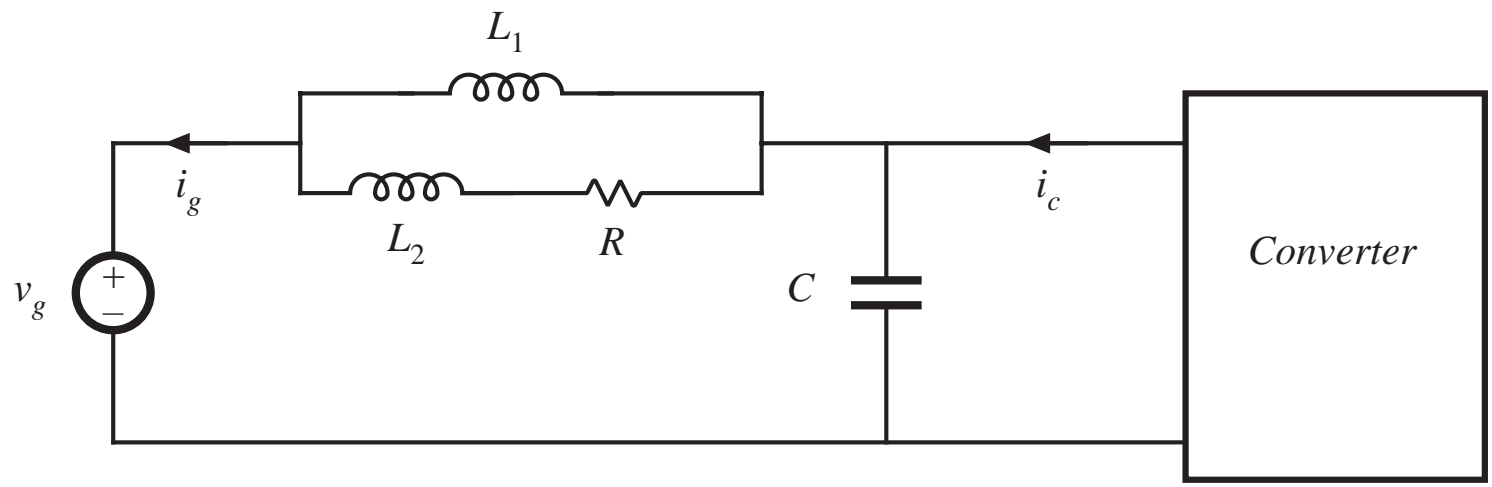

$$G(s) = \frac{i_g(s)}{i_c(s)} = \frac{1 + s\,\dfrac{L_1 + L_2}{R}}{1 + s\,\dfrac{L_1 + L_2}{R} + s^2 L_1 C + s^3\,\dfrac{L_1 L_2 C}{R}}$$

Example

Approximate factorization of a third-order denominator

The filter transfer function from the previous slide is

$$G(s) = \frac{i_g(s)}{i_c(s)} = \frac{1 + s\,\dfrac{L_1 + L_2}{R}}{1 + s\,\dfrac{L_1 + L_2}{R} + s^2 L_1 C + s^3\,\dfrac{L_1 L_2 C}{R}}$$

—contains a third-order denominator, with the following coefficients:

$$a_1 = \frac{L_1 + L_2}{R}$$

$$a_2 = L_1 C$$

$$a_3 = \frac{L_1 L_2 C}{R}$$

Real roots case

Factorization as three real roots:

$$\left(1 + s\,\frac{L_1 + L_2}{R}\right)\left(1 + sRC\,\frac{L_1}{L_1 + L_2}\right)\left(1 + s\,\frac{L_2}{R}\right)$$

This approximate analytical factorization is justified provided

$$\frac{L_1 + L_2}{R} >> RC\,\frac{L_1}{L_1 + L_2} >> \frac{L_2}{R}$$

Note that these inequalities cannot be satisfied unless $L_1 >> L_2$. The above inequalities can then be further simplified to

$$\frac{L_1}{R} >> RC >> \frac{L_2}{R}$$

And the factored polynomial reduces to

$$\left(1 + s\,\frac{L_1}{R}\right)\left(1 + sRC\right)\left(1 + s\,\frac{L_2}{R}\right)$$

- *Illustrates in a simple way how the roots depend on the element values*

When the second inequality is violated

$$\frac{L_1 + L_2}{R} >> RC \frac{L_1}{L_1 + L_2} \quad \not>> \quad \frac{L_2}{R}$$

↑
not
satisfied

Then leave the second and third roots in quadratic form:

$$P(s) = \left(1 + a_1 s\right)\left(1 + \frac{a_2}{a_1} s + \frac{a_3}{a_1} s^2\right)$$

which is

$$\left(1 + s \frac{L_1 + L_2}{R}\right)\left(1 + sRC \frac{L_1}{L_1 + L_2} + s^2 L_1 || L_2 C\right)$$

Validity of the approximation

This is valid provided

$$\frac{L_1 + L_2}{R} >> RC \quad \frac{L_1}{L_1 + L_2} >> \frac{L_1 || L_2}{L_1 + L_2} RC \qquad \text{(use } a_0 = 1\text{)}$$

These inequalities are equivalent to

$$L_1 >> L_2, \quad \text{and} \quad \frac{L_1}{R} >> RC$$

It is no longer required that $RC >> L_2/R$

The polynomial can therefore be written in the simplified form

$$\left(1 + s\frac{L_1}{R}\right)\left(1 + sRC + s^2 L_2 C\right)$$

When the first inequality is violated

$$\frac{L_1 + L_2}{R} \not\gg RC\frac{L_1}{L_1 + L_2} >> \frac{L_2}{R}$$

↑
not
satisfied

Then leave the first and second roots in quadratic form:

$$P(s) = \left(1 + a_1 s + a_2 s^2\right)\left(1 + \frac{a_3}{a_2}\, s\right)$$

which is

$$\left(1 + s\,\frac{L_1 + L_2}{R} + s^2 L_1 C\right)\left(1 + s\,\frac{L_2}{R}\right)$$

Validity of the approximation

This is valid provided

$$\frac{L_1 RC}{L_2} >> \frac{L_1 + L_2}{R} >> \frac{L_2}{R}$$

These inequalities are equivalent to

$$L_1 >> L_2, \quad \text{and} \quad RC >> \frac{L_2}{R}$$

It is no longer required that $L_1/R >> RC$

The polynomial can therefore be written in the simplified form

$$\left(1 + s\frac{L_1}{R} + s^2 L_1 C\right)\left(1 + s\frac{L_2}{R}\right)$$

8.2. Analysis of converter transfer functions

8.2.1. Example: transfer functions of the buck-boost converter

8.2.2. Transfer functions of some basic CCM converters

8.2.3. Physical origins of the right half-plane zero in converters

8.2.1. Example: transfer functions of the buck-boost converter

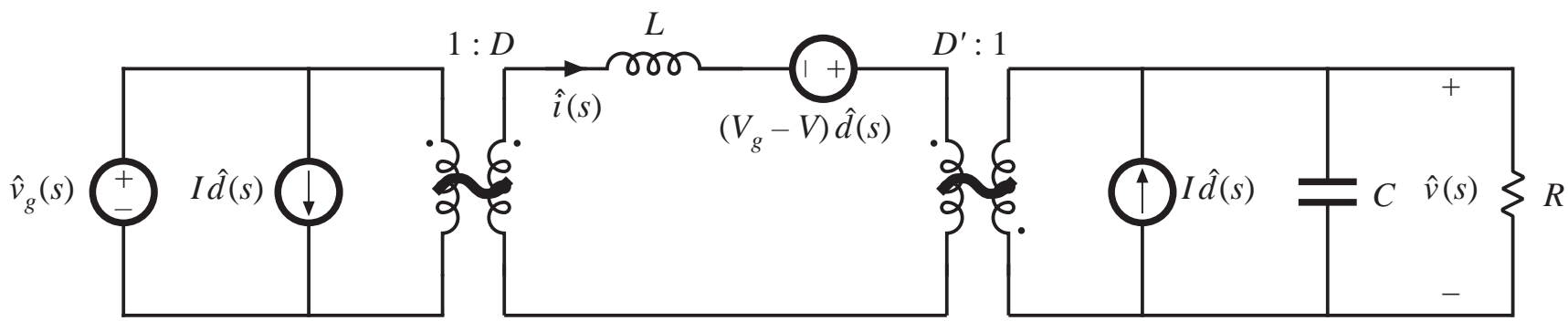

Small-signal ac model of the buck-boost converter, derived in Chapter 7:

Definition of transfer functions

The converter contains two inputs, $\hat{d}(s)$ and $\hat{v}_g(s)$ and one output, $\hat{v}(s)$

Hence, the ac output voltage variations can be expressed as the superposition of terms arising from the two inputs:

$$\hat{v}(s) = G_{vd}(s)\ \hat{d}(s) + G_{vg}(s)\ \hat{v}_g(s)$$

The control-to-output and line-to-output transfer functions can be defined as

$$G_{vd}(s) = \left.\frac{\hat{v}(s)}{\hat{d}(s)}\right|_{\hat{v}_g(s)=0} \quad \text{and} \quad G_{vg}(s) = \left.\frac{\hat{v}(s)}{\hat{v}_g(s)}\right|_{\hat{d}(s)=0}$$

Derivation of line-to-output transfer function $G_{vg}(s)$

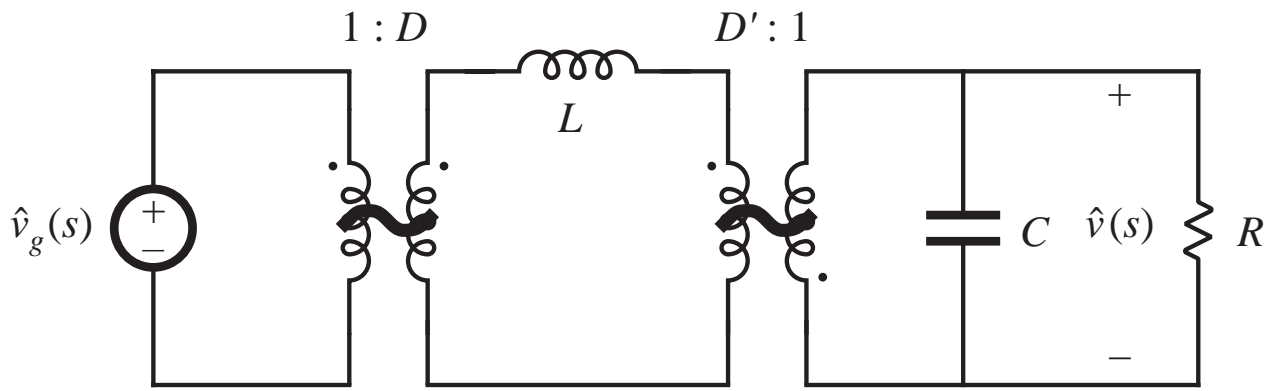

Set $\hat{d}$ sources to zero:

Push elements through transformers to output side:

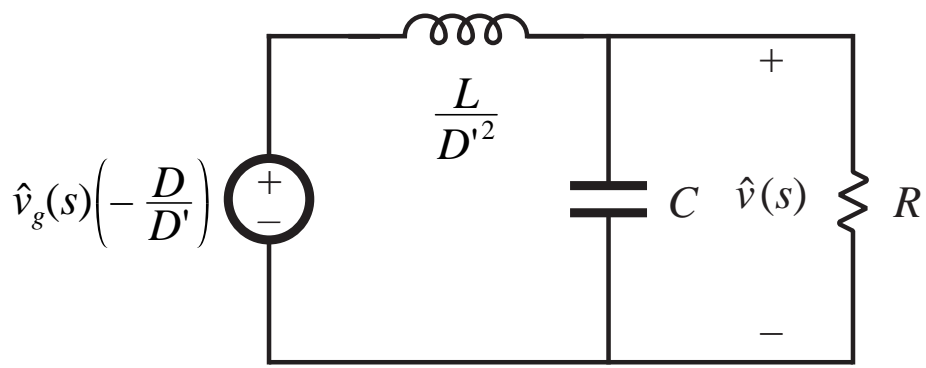

Derivation of transfer functions

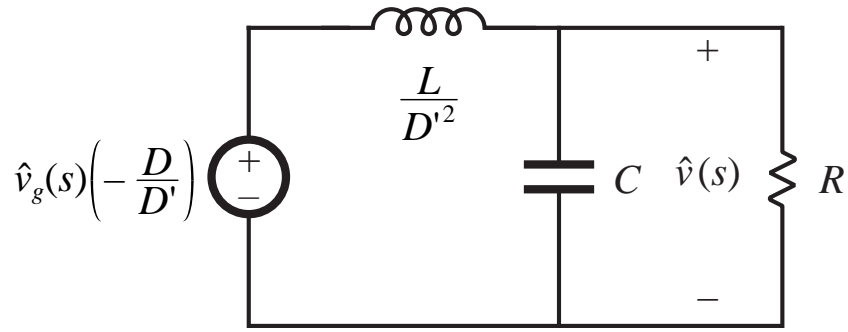

Use voltage divider formula
to solve for transfer function:

$$G_{vg}(s) = \left.\frac{\hat{v}(s)}{\hat{v}_g(s)}\right|_{\hat{d}(s)=0} = -\frac{D}{D'}\frac{\left(R \parallel \frac{1}{sC}\right)}{\frac{sL}{D'^2} + \left(R \parallel \frac{1}{sC}\right)}$$

Expand parallel combination and express as a rational fraction:

$$G_{vg}(s) = \left(-\frac{D}{D'}\right)\frac{\left(\frac{R}{1+sRC}\right)}{\frac{sL}{D'^2} + \left(\frac{R}{1+sRC}\right)}$$

$$= \left(-\frac{D}{D'}\right)\frac{R}{R + \frac{sL}{D'^2} + \frac{s^2RLC}{D'^2}}$$

We aren't done yet! Need to write in normalized form, where the coefficient of s^0 is 1, and then identify salient features

Derivation of transfer functions

Divide numerator and denominator by R. Result: the line-to-output transfer function is

$$G_{vg}(s) = \left.\frac{\hat{v}(s)}{\hat{v}_g(s)}\right|_{\hat{d}(s)=0} = \left(-\frac{D}{D'}\right)\frac{1}{1 + s\,\dfrac{L}{D'^2 R} + s^2\,\dfrac{LC}{D'^2}}$$

which is of the following standard form:

$$G_{vg}(s) = G_{g0}\,\frac{1}{1 + \dfrac{s}{Q\omega_0} + \left(\dfrac{s}{\omega_0}\right)^2}$$

Salient features of the line-to-output transfer function

Equate standard form to derived transfer function, to determine expressions for the salient features:

$$G_{g0} = -\frac{D}{D'}$$

$$\frac{1}{\omega_0^2} = \frac{LC}{D'^2} \qquad \omega_0 = \frac{D'}{\sqrt{LC}}$$

$$\frac{1}{Q\omega_0} = \frac{L}{D'^2 R} \qquad Q = D'R\sqrt{\frac{C}{L}}$$

Derivation of control-to-output transfer function $G_{vd}(s)$

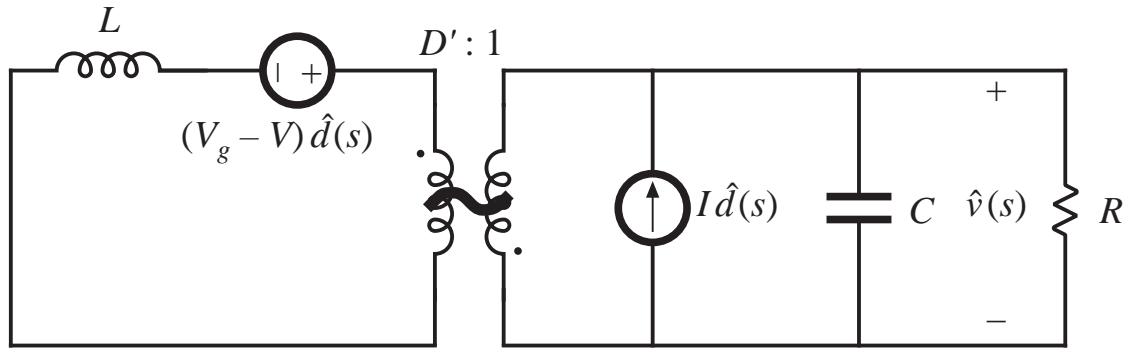

In small-signal model, set $\hat{v}_g$ source to zero:

Push all elements to output side of transformer:

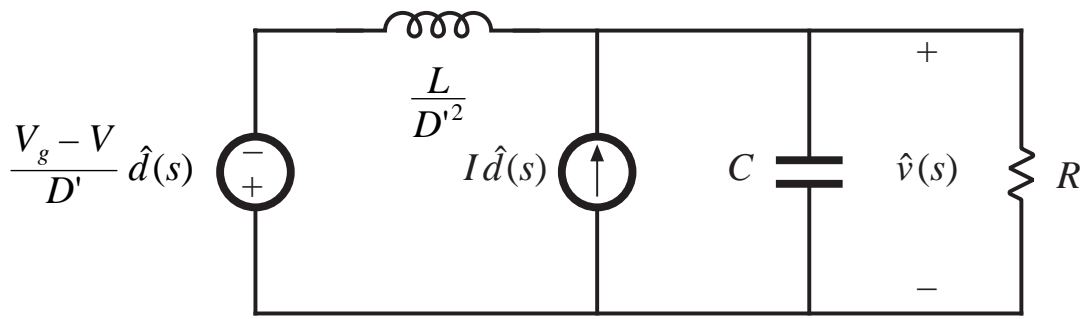

There are two $\hat{d}$ sources. One way to solve the model is to use superposition, expressing the output $\hat{v}$ as a sum of terms arising from the two sources.

Superposition

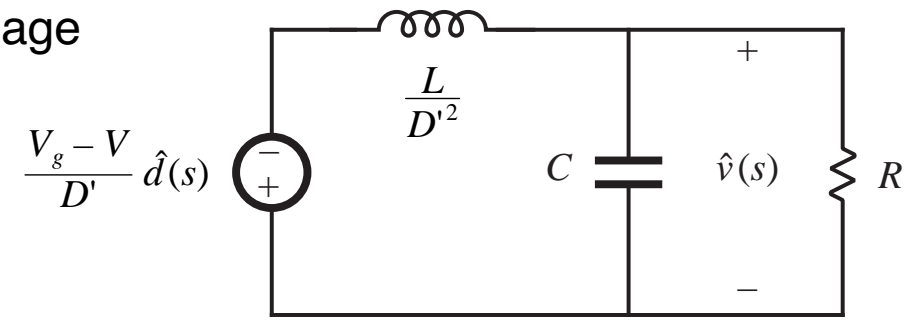

With the voltage source only:

$$\frac{\hat{v}(s)}{\hat{d}(s)} = \left(-\frac{V_g - V}{D'}\right)\frac{\left(R \parallel \frac{1}{sC}\right)}{\frac{sL}{D'^2} + \left(R \parallel \frac{1}{sC}\right)}$$

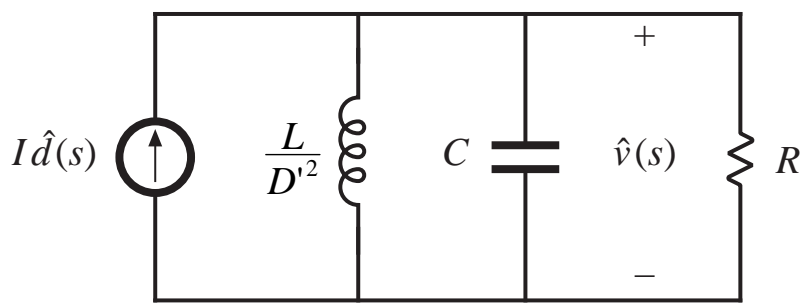

With the current source alone:

$$\frac{\hat{v}(s)}{\hat{d}(s)} = I\left(\frac{sL}{D'^2} \parallel R \parallel \frac{1}{sC}\right)$$

Total:

$$G_{vd}(s) = \left(-\frac{V_g - V}{D'}\right)\frac{\left(R \parallel \frac{1}{sC}\right)}{\frac{sL}{D'^2} + \left(R \parallel \frac{1}{sC}\right)} + I\left(\frac{sL}{D'^2} \parallel R \parallel \frac{1}{sC}\right)$$

Control-to-output transfer function

Express in normalized form:

$$G_{vd}(s) = \left.\frac{\hat{v}(s)}{\hat{d}(s)}\right|_{\hat{v}_g(s)=0} = \left(-\frac{V_g - V}{D'^2}\right) \frac{\left(1 - s\,\dfrac{LI}{V_g - V}\right)}{\left(1 + s\,\dfrac{L}{D'^2\,R} + s^2\,\dfrac{LC}{D'^2}\right)}$$

This is of the following standard form:

$$G_{vd}(s) = G_{d0}\,\frac{\left(1 - \dfrac{s}{\omega_z}\right)}{\left(1 + \dfrac{s}{Q\omega_0} + \left(\dfrac{s}{\omega_0}\right)^2\right)}$$

Salient features of control-to-output transfer function

$$G_{d0} = -\frac{V_g - V}{D'} = -\frac{V_g}{D'^2} = \frac{V}{DD'}$$

$$\omega_z = \frac{V_g - V}{L\,I} = \frac{D'\,R}{D\,L} \qquad \text{(RHP)}$$

$$\omega_0 = \frac{D'}{\sqrt{LC}}$$

$$Q = D'R\sqrt{\frac{C}{L}}$$

— Simplified using the dc relations:

$$V = -\frac{D}{D'}\,V_g$$

$$I = -\frac{V}{D'\,R}$$

Plug in numerical values

Suppose we are given the following numerical values:

$$D = 0.6$$
$$R = 10\Omega$$
$$V_g = 30\text{V}$$
$$L = 160\mu\text{H}$$
$$C = 160\mu\text{F}$$

Then the salient features have the following numerical values:

$$\left| G_{g0} \right| = \frac{D}{D'} = 1.5 \Rightarrow 3.5 \text{ dB}$$

$$\left| G_{d0} \right| = \frac{\left| V \right|}{DD'} = 187.5 \text{ V} \Rightarrow 45.5 \text{ dBV}$$

$$f_0 = \frac{\omega_0}{2\pi} = \frac{D'}{2\pi\sqrt{LC}} = 400 \text{ Hz}$$

$$Q = D'R\sqrt{\frac{C}{L}} = 4 \Rightarrow 12 \text{ dB}$$

$$f_z = \frac{\omega_z}{2\pi} = \frac{D'^2 R}{2\pi DL} = 2.65 \text{ kHz}$$

Bode plot: control-to-output transfer function

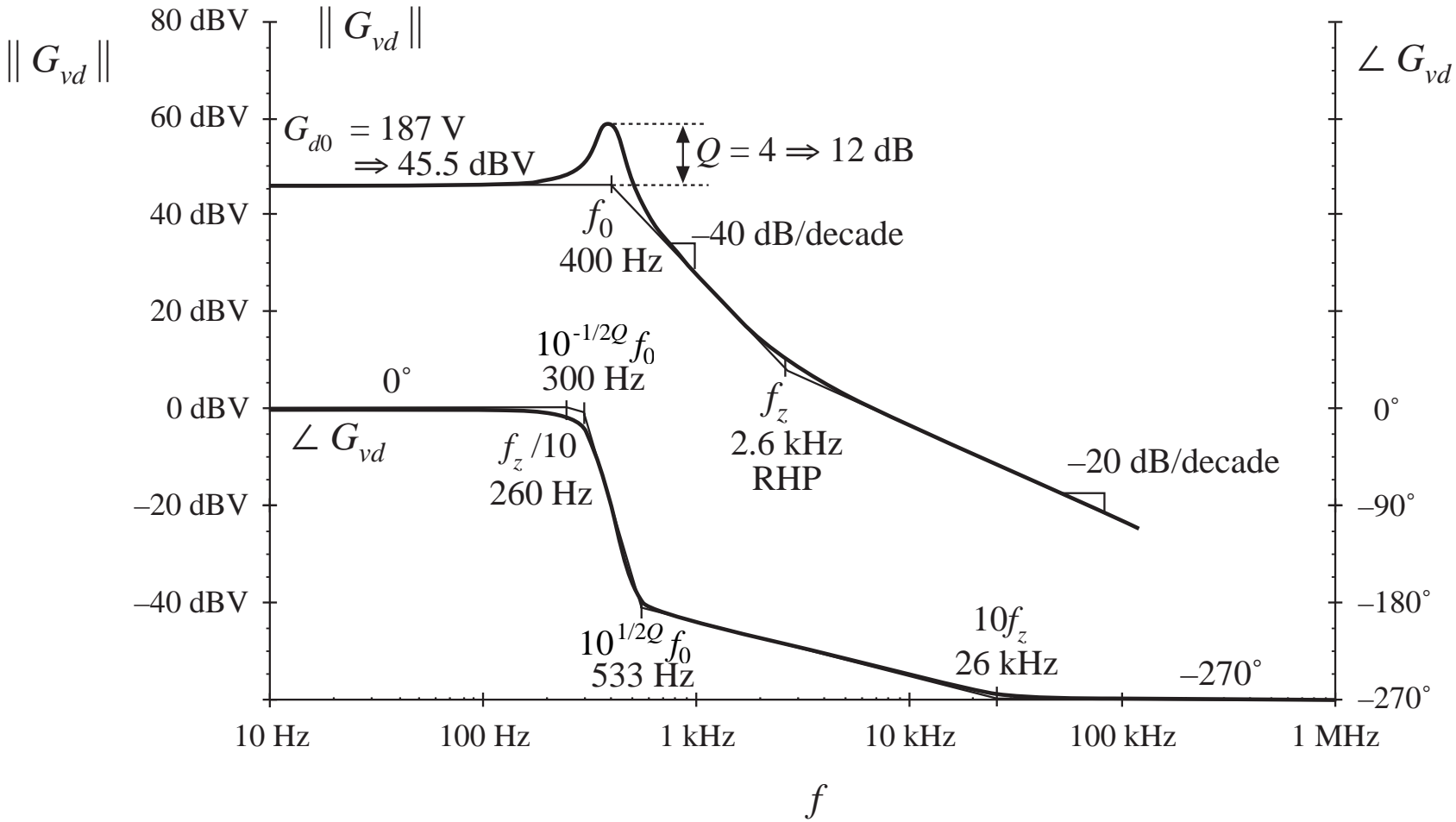

Bode plot: line-to-output transfer function

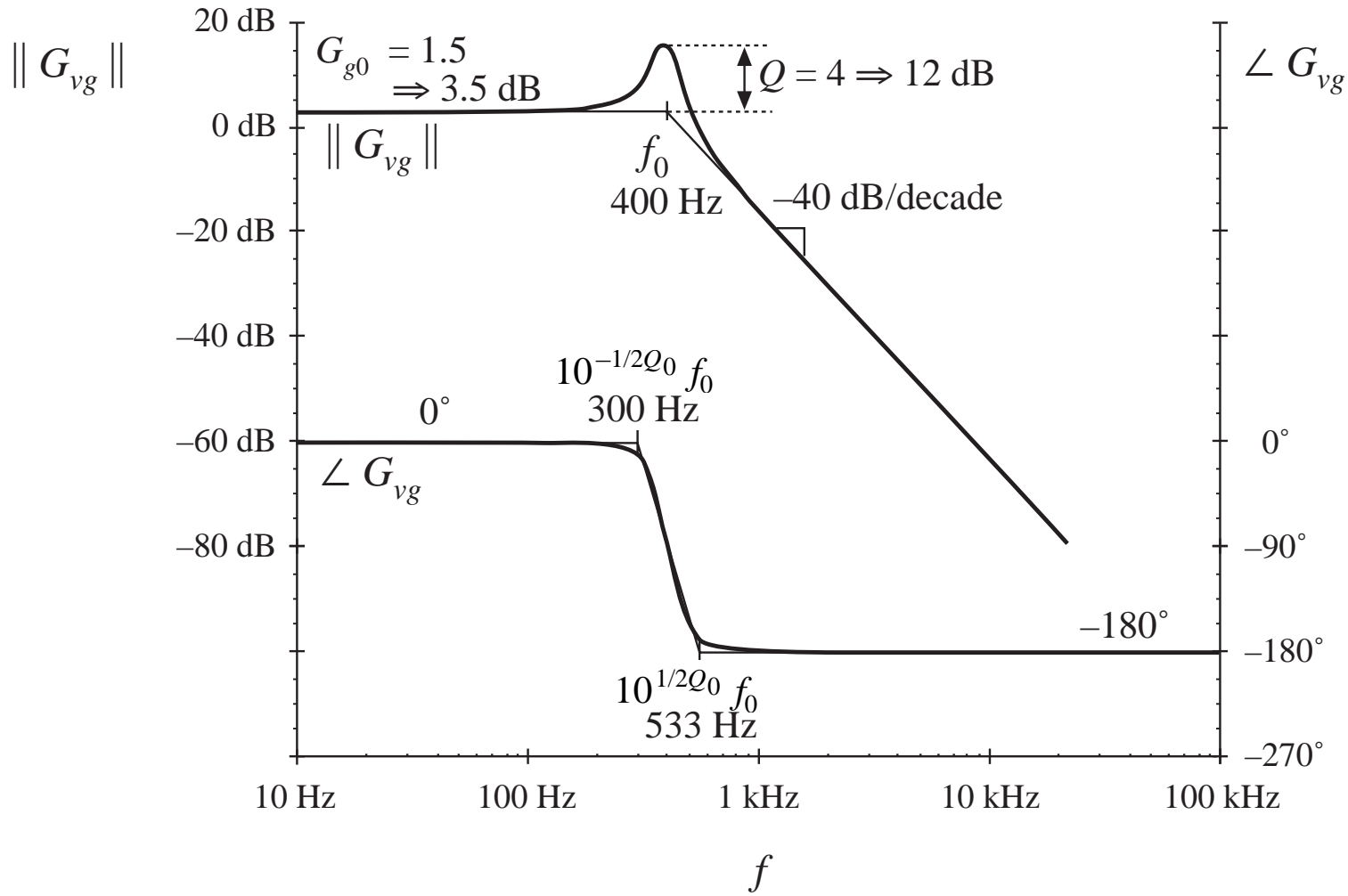

8.2.2. Transfer functions of some basic CCM converters

Table 8.2. Salient features of the small-signal CCM transfer functions of some basic dc-dc converters

Converter	G_{g0}	G_{d0}	ω_0	Q	ω_z
buck	D	$\frac{V}{D}$	$\frac{1}{\sqrt{LC}}$	$R\sqrt{\frac{C}{L}}$	∞
boost	$\frac{1}{D'}$	$\frac{V}{D'}$	$\frac{D'}{\sqrt{LC}}$	$D'R\sqrt{\frac{C}{L}}$	$\frac{D'^2R}{L}$
buck-boost	$-\frac{D}{D'}$	$\frac{V}{D\,D'^2}$	$\frac{D'}{\sqrt{LC}}$	$D'R\sqrt{\frac{C}{L}}$	$\frac{D'^2R}{D\,L}$

where the transfer functions are written in the standard forms

$$G_{vd}(s) = G_{d0}\,\frac{\left(1 - \frac{s}{\omega_z}\right)}{\left(1 + \frac{s}{Q\omega_0} + \left(\frac{s}{\omega_0}\right)^2\right)}$$

$$G_{vg}(s) = G_{g0}\,\frac{1}{1 + \frac{s}{Q\omega_0} + \left(\frac{s}{\omega_0}\right)^2}$$

8.2.3.

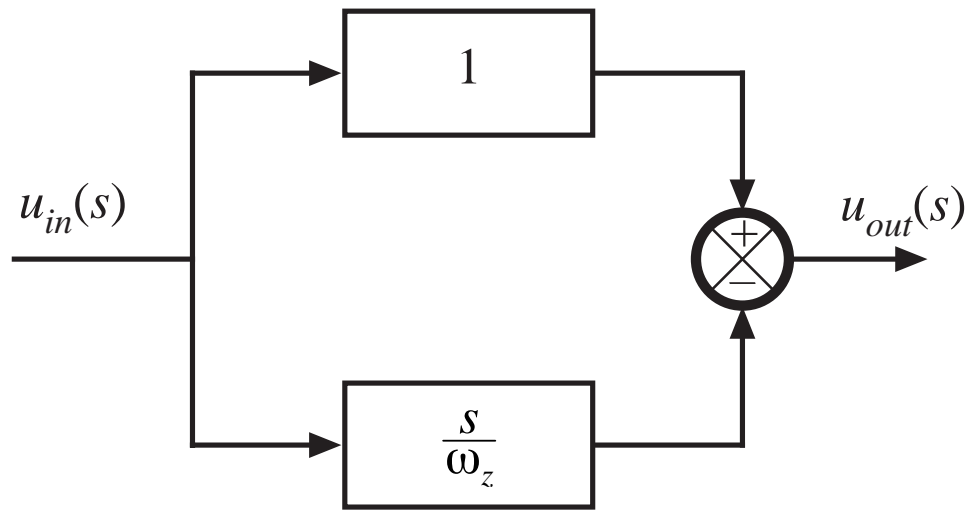

Physical origins of the right half-plane zero

$$G(s) = \left(1 - \frac{s}{\omega_0}\right)$$

- *phase reversal at high frequency*
- *transient response: output initially tends in wrong direction*

Two converters whose CCM control-to-output transfer functions exhibit RHP zeroes

$$\left\langle i_D \right\rangle_{T_s} = d' \left\langle i_L \right\rangle_{T_s}$$

Boost

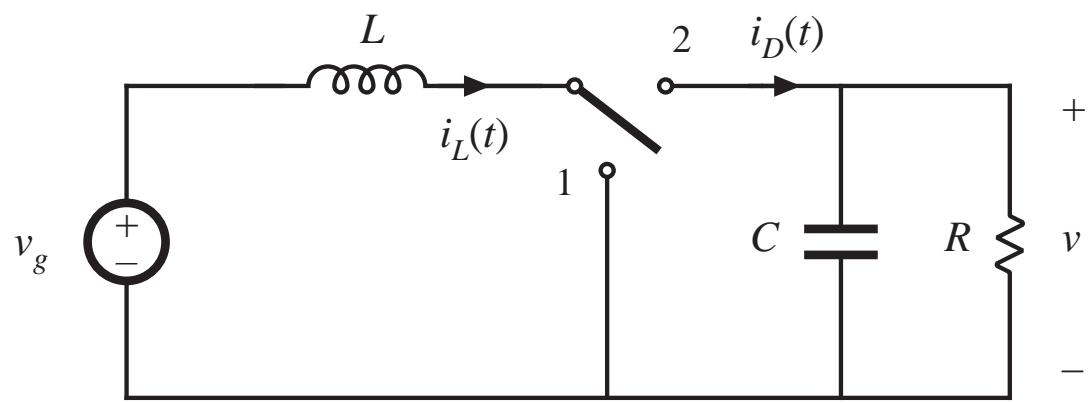

Buck-boost

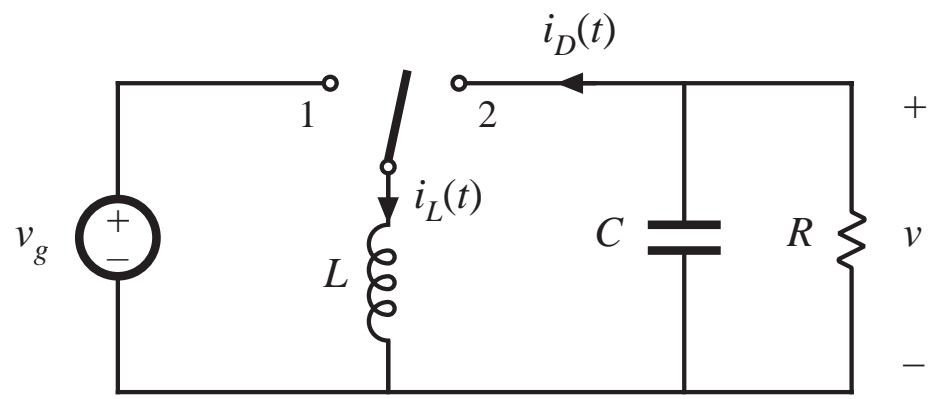

Waveforms, step increase in duty cycle

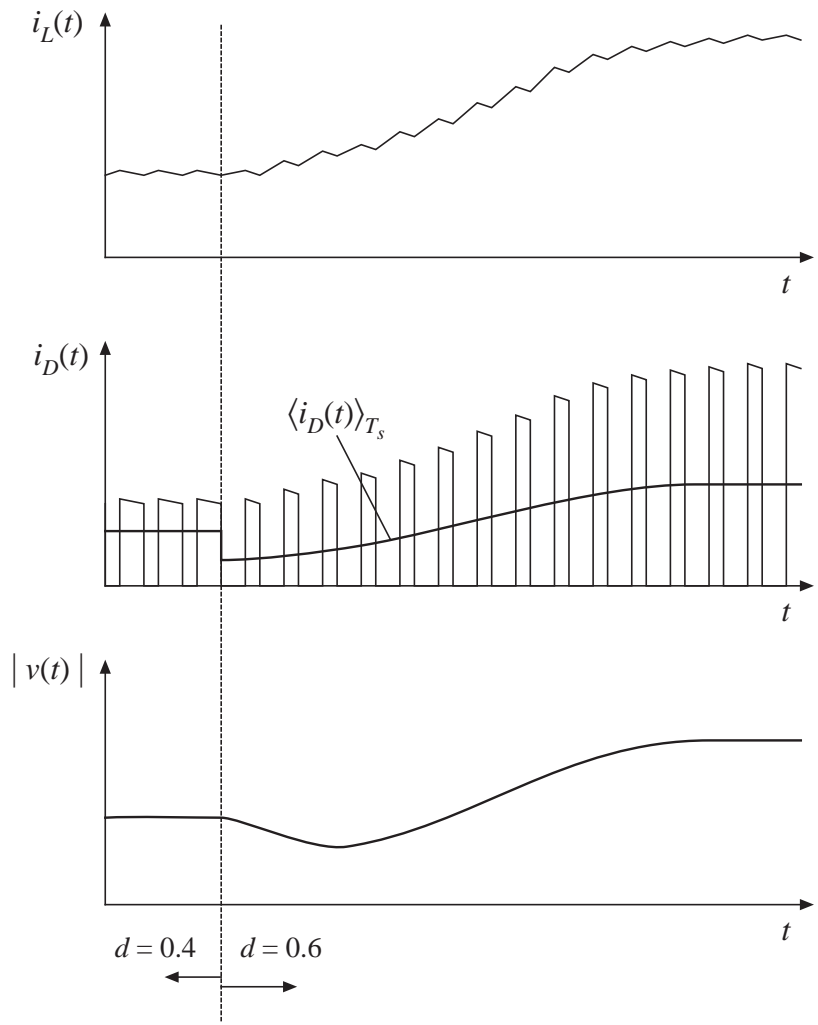

$$\left\langle i_D \right\rangle_{T_s} = d' \left\langle i_L \right\rangle_{T_s}$$

- Increasing $d(t)$ causes the average diode current to initially decrease
- As inductor current increases to its new equilibrium value, average diode current eventually increases

Impedance graph paper

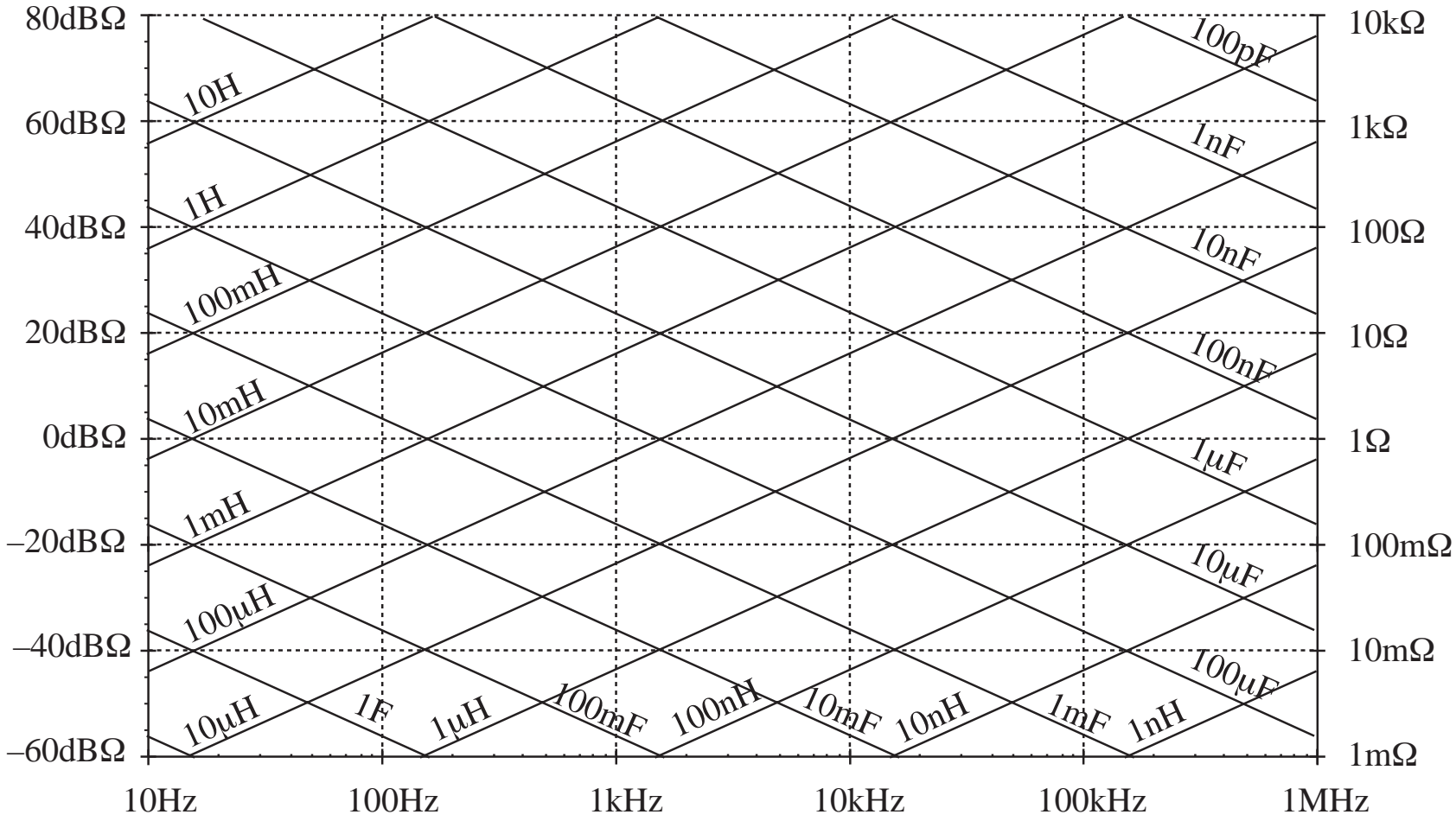

Transfer functions predicted by canonical model

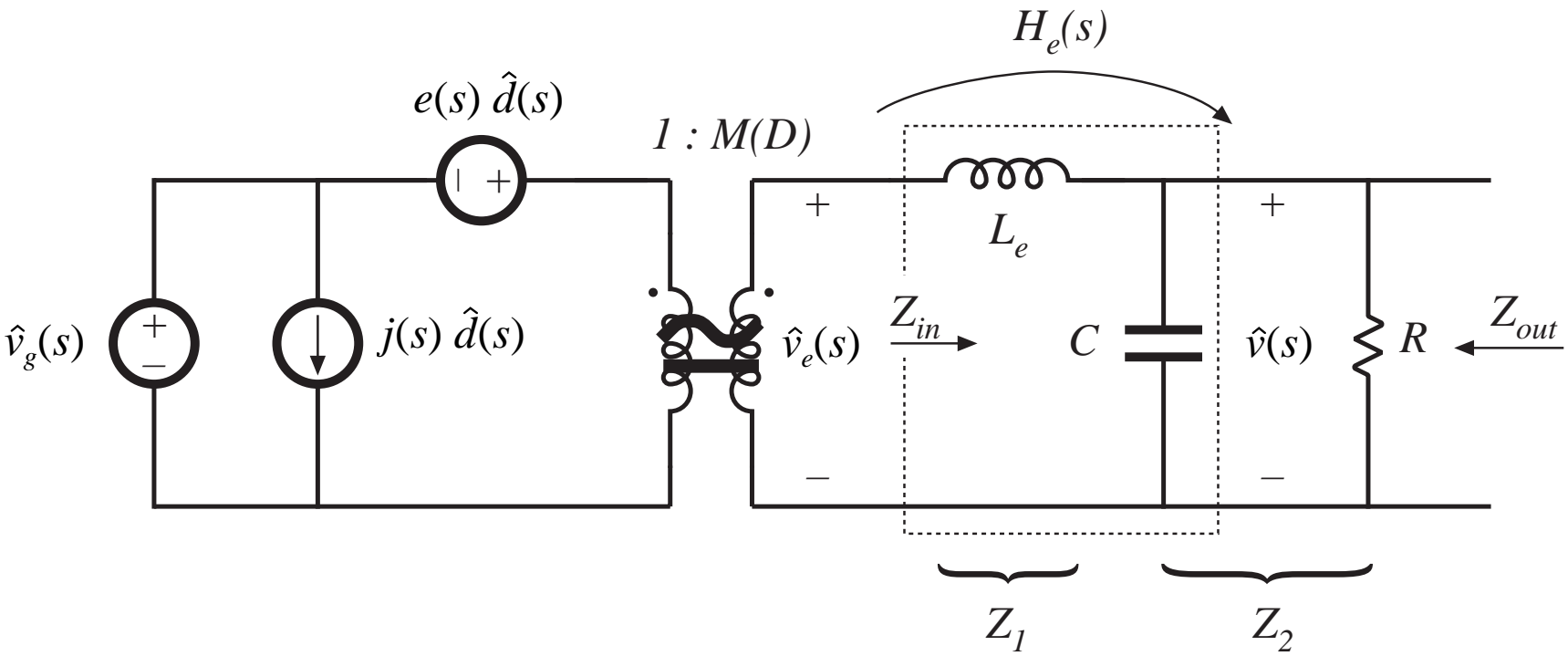

Output impedance Z_{out}: set sources to zero

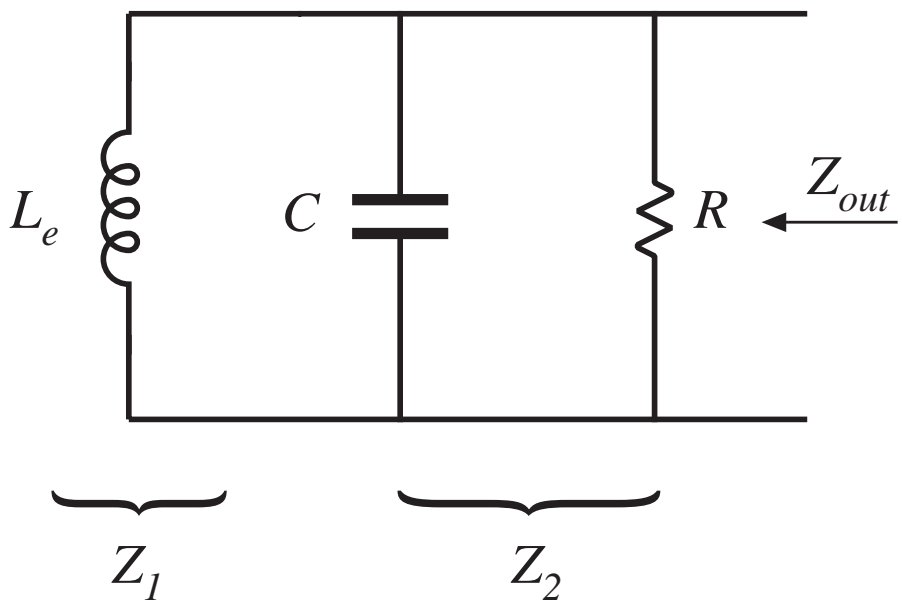

$$Z_{out} = Z_1 \parallel Z_2$$

Graphical construction of output impedance

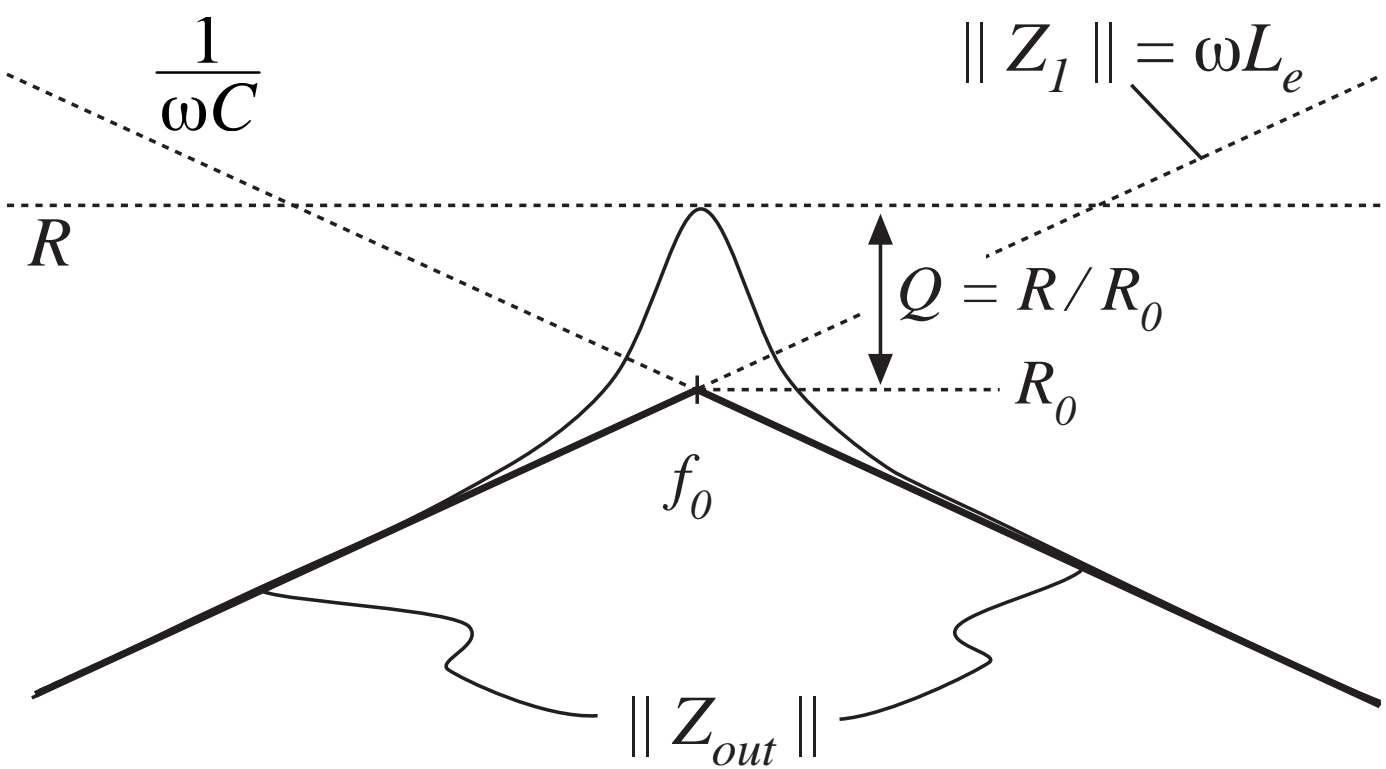

Graphical construction of filter effective transfer function

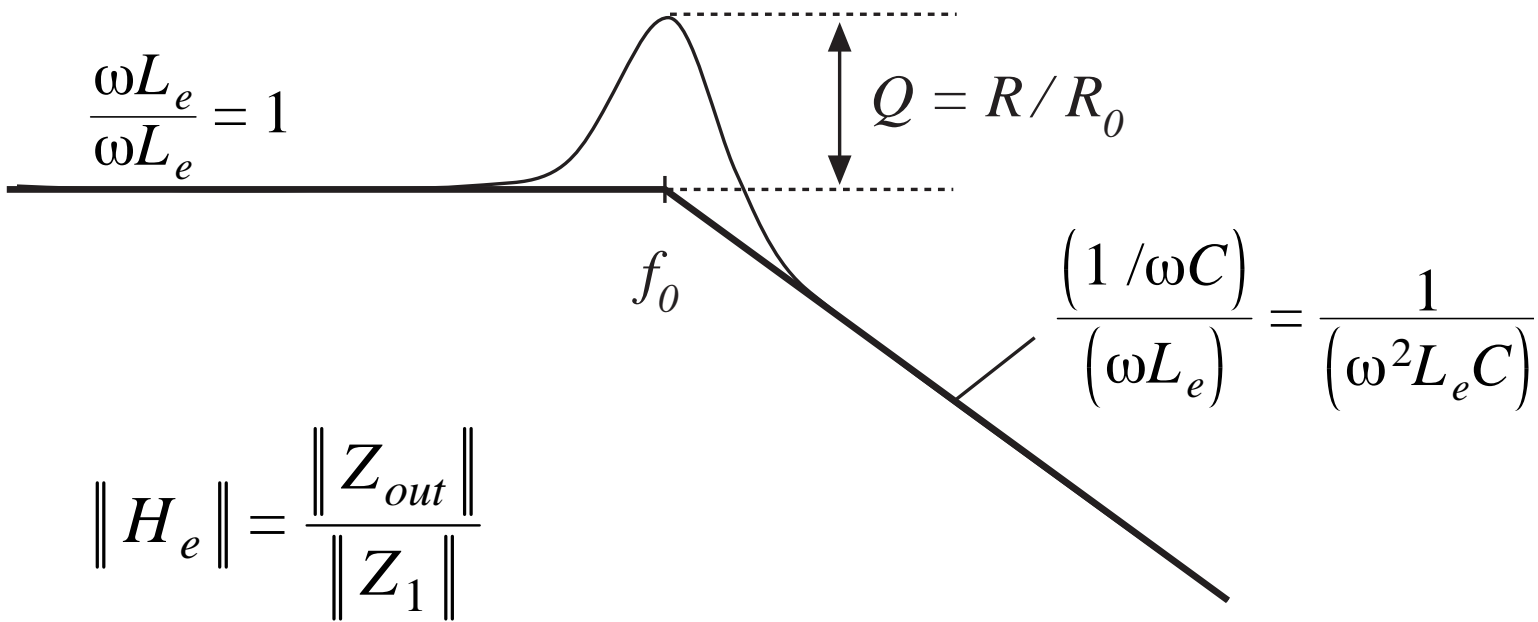

$$\| H_e \| = \frac{\| Z_{out} \|}{\| Z_1 \|}$$

Boost and buck-boost converters: $L_e = L / D'^2$

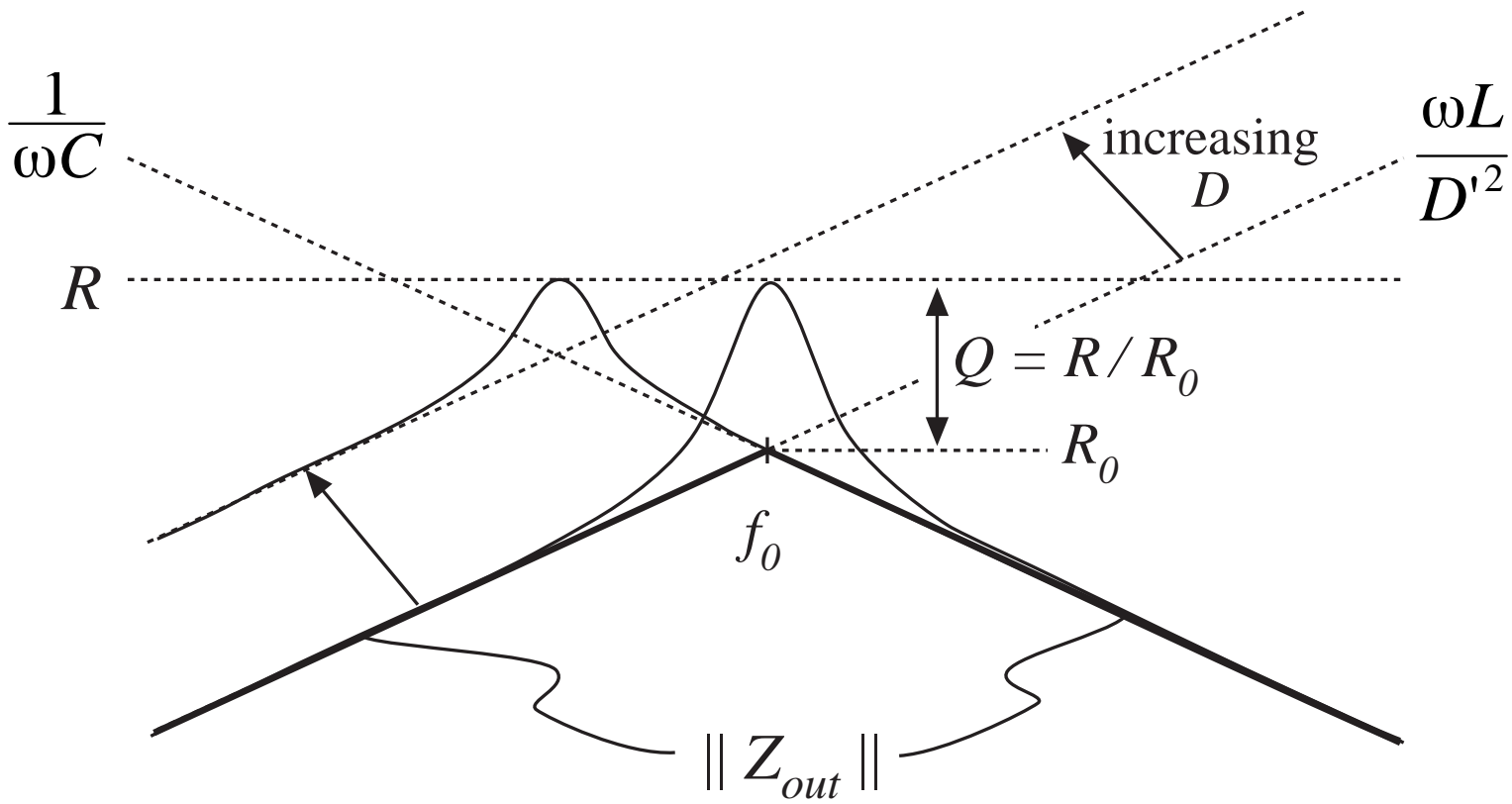

8.4.

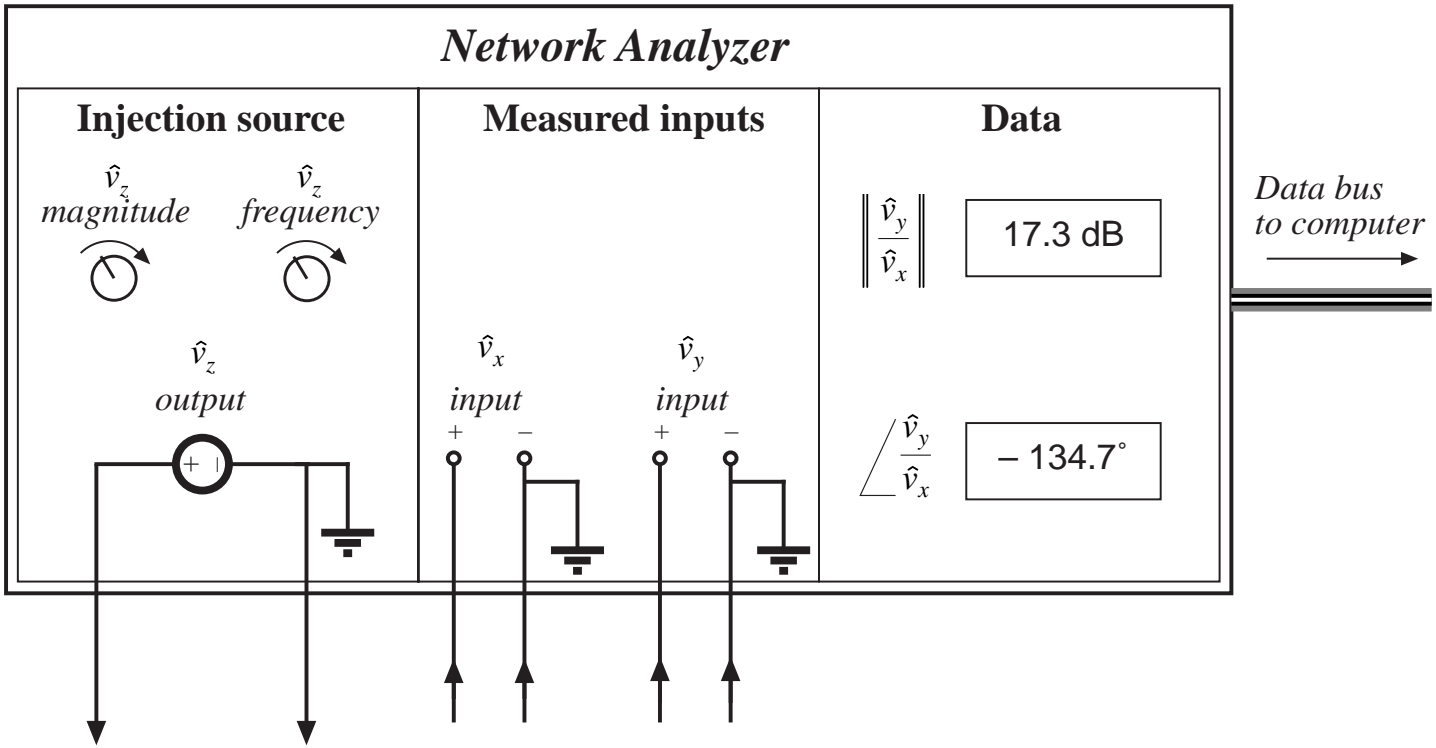

Measurement of ac transfer functions and impedances

Swept sinusoidal measurements

- Injection source produces sinusoid $\hat{v}_z$ of controllable amplitude and frequency
- Signal inputs $\hat{v}_x$ and $\hat{v}_y$ perform function of narrowband tracking voltmeter:

  Component of input at injection source frequency is measured

  Narrowband function is essential: switching harmonics and other noise components are removed
- Network analyzer measures

$$\left\| \frac{\hat{v}_y}{\hat{v}_x} \right\| \quad \text{and} \quad \angle \frac{\hat{v}_y}{\hat{v}_x}$$

Measurement of an ac transfer function

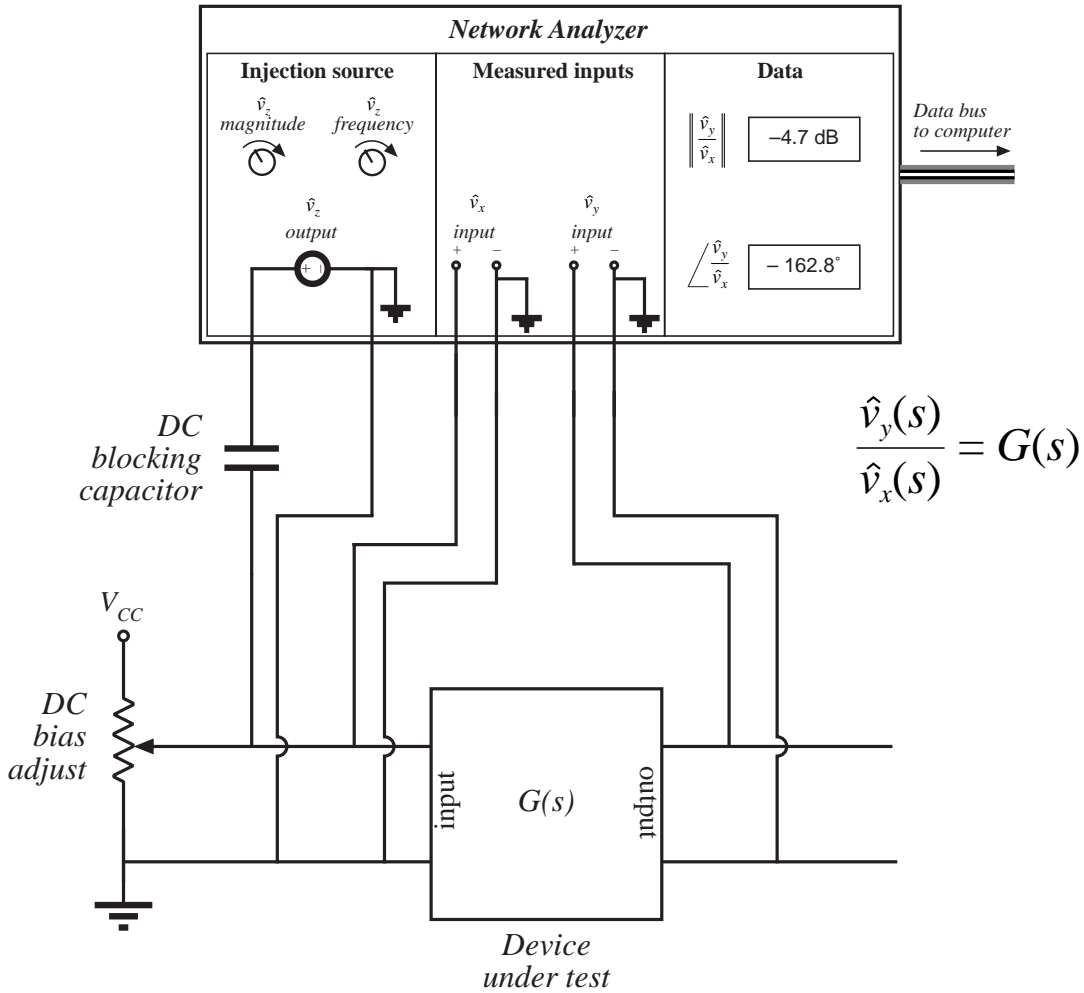

$$\frac{\hat{v}_y(s)}{\hat{v}_x(s)} = G(s)$$

- Potentiometer establishes correct quiescent operating point
- Injection sinusoid coupled to device input via dc blocking capacitor
- Actual device input and output voltages are measured as $\hat{v}_x$ and $\hat{v}_y$
- Dynamics of blocking capacitor are irrelevant

Measurement of an output impedance

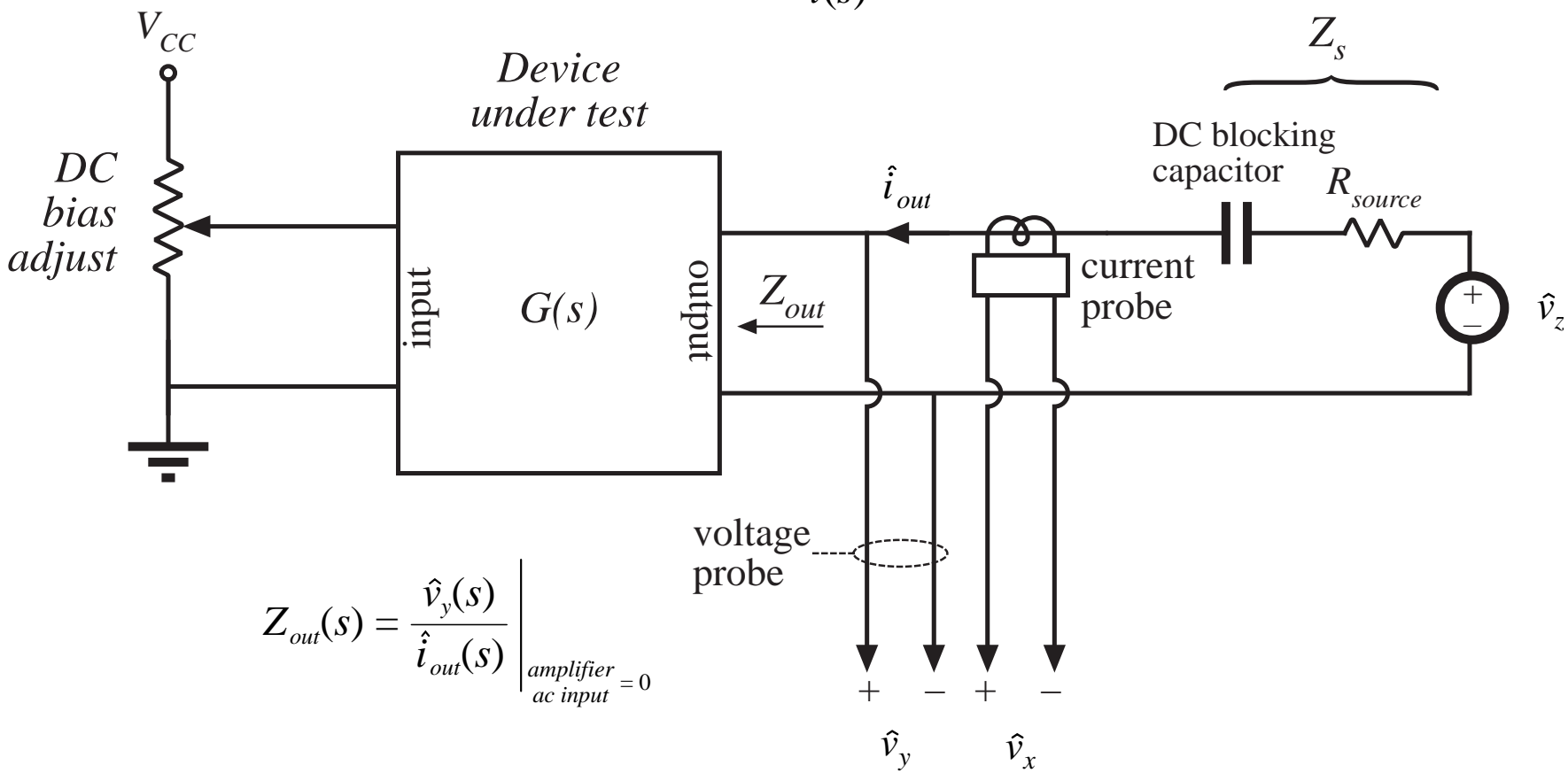

$$Z(s) = \frac{\hat{v}(s)}{\hat{i}(s)}$$

$$Z_{out}(s) = \left.\frac{\hat{v}_y(s)}{\hat{i}_{out}(s)}\right|_{\substack{amplifier \\ ac\ input}} = 0$$

Measurement of output impedance

- Treat output impedance as transfer function from output current to output voltage:

$$Z(s) = \frac{\hat{v}(s)}{\hat{i}(s)} \qquad Z_{out}(s) = \left. \frac{\hat{v}_y(s)}{\hat{i}_{out}(s)} \right|_{\substack{amplifier \\ ac\ input}} = 0$$

- Potentiometer at device input port establishes correct quiescent operating point
- Current probe produces voltage proportional to current; this voltage is connected to network analyzer channel $\hat{v}_x$
- Network analyzer result must be multiplied by appropriate factor, to account for scale factors of current and voltage probes

Measurement of small impedances

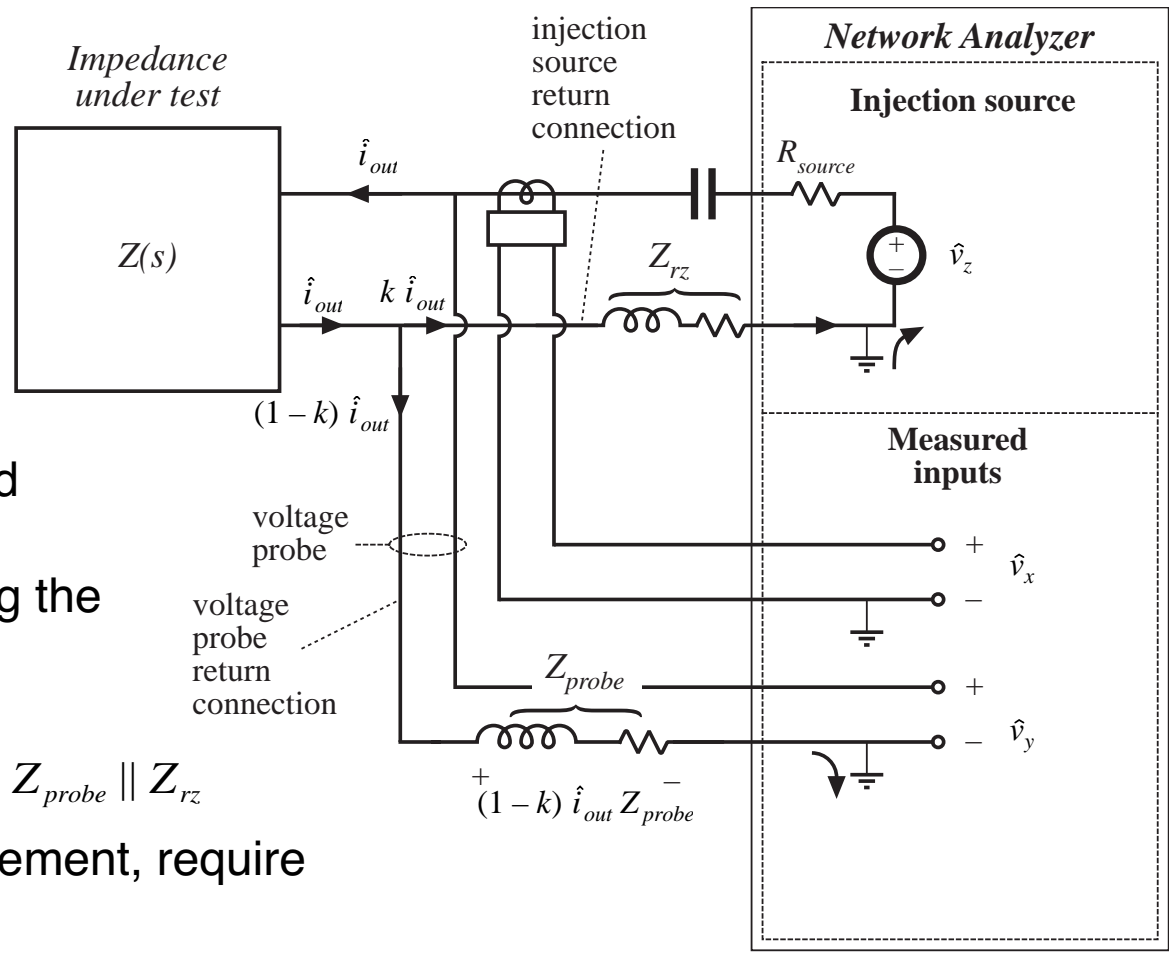

Grounding problems cause measurement to fail:

Injection current can return to analyzer via two paths. Injection current which returns via voltage probe ground induces voltage drop in voltage probe, corrupting the measurement. Network analyzer measures

$$Z + (1-k)\, Z_{probe} = Z + Z_{probe} \parallel Z_{rz}$$

For an accurate measurement, require

$$\| Z \| >> \left\| \left(Z_{probe} \parallel Z_{rz} \right) \right\|$$

Improved measurement: add isolation transformer

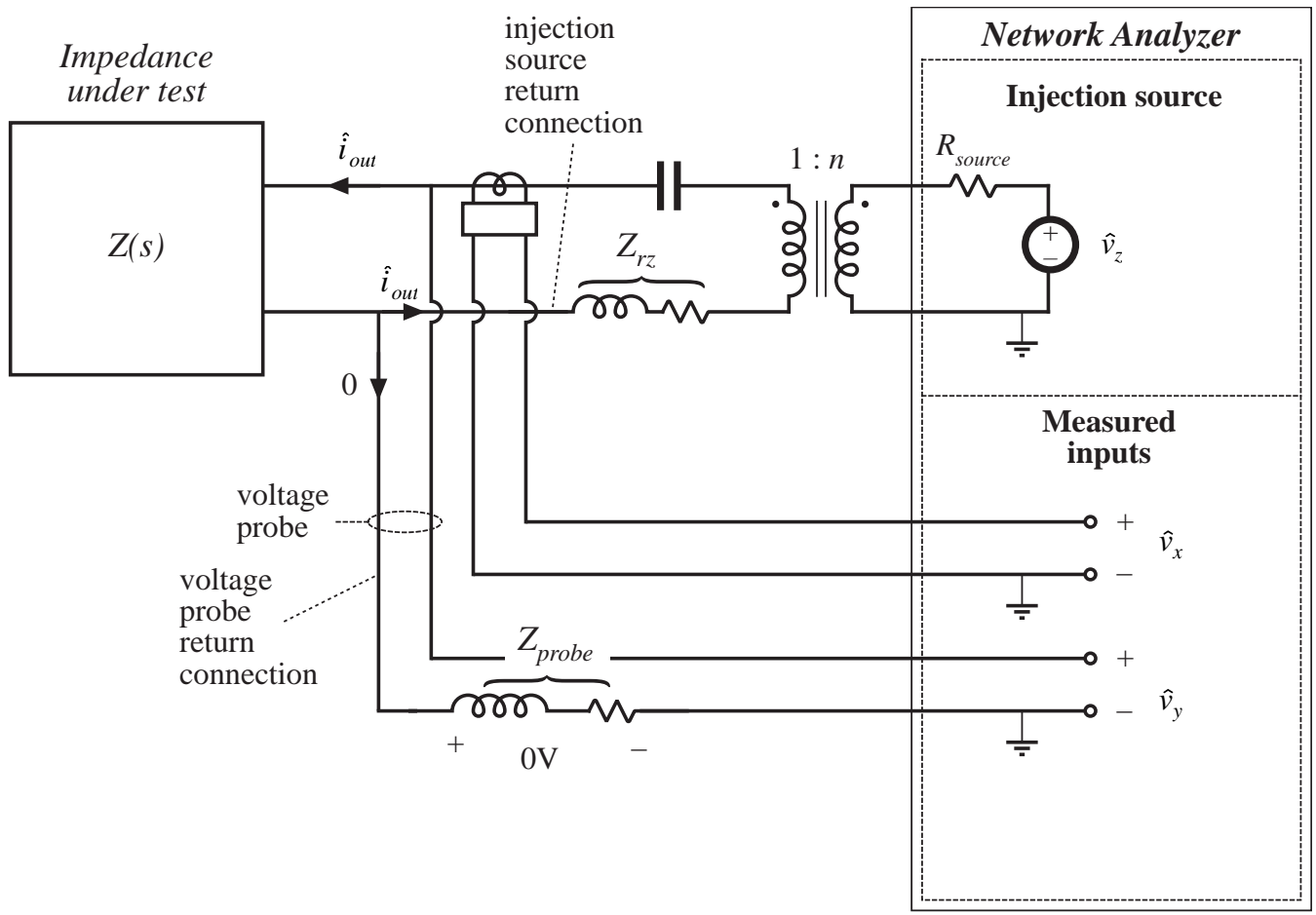

Injection current must now return entirely through transformer. No additional voltage is induced in voltage probe ground connection

8.5. Summary of key points

1. The magnitude Bode diagrams of functions which vary as $(f / f_0)n$ have slopes equal to $20n$ dB per decade, and pass through 0dB at $f = f_0$.
2. It is good practice to express transfer functions in normalized pole-zero form; this form directly exposes expressions for the salient features of the response, i.e., the corner frequencies, reference gain, etc.
3. The right half-plane zero exhibits the magnitude response of the left half-plane zero, but the phase response of the pole.
4. Poles and zeroes can be expressed in frequency-inverted form, when it is desirable to refer the gain to a high-frequency asymptote.

Summary of key points

5. A two-pole response can be written in the standard normalized form of Eq. (8-53). When $Q > 0.5$, the poles are complex conjugates. The magnitude response then exhibits peaking in the vicinity of the corner frequency, with an exact value of Q at $f = f_0$. High Q also causes the phase to change sharply near the corner frequency.

6. When the Q is less than 0.5, the two pole response can be plotted as two real poles. The low- Q approximation predicts that the two poles occur at frequencies f_0 / Q and Qf_0. These frequencies are within 10% of the exact values for $Q \leq 0.3$.

7. The low- Q approximation can be extended to find approximate roots of an arbitrary degree polynomial. Approximate analytical expressions for the salient features can be derived. Numerical values are used to justify the approximations.

Summary of key points

8. Salient features of the transfer functions of the buck, boost, and buck-boost converters are tabulated in section 8.2.2. The line-to-output transfer functions of these converters contain two poles. Their control-to-output transfer functions contain two poles, and may additionally contain a right half-pland zero.

9. Approximate magnitude asymptotes of impedances and transfer functions can be easily derived by graphical construction. This approach is a useful supplement to conventional analysis, because it yields physical insight into the circuit behavior, and because it exposes suitable approximations. Several examples, including the impedances of basic series and parallel resonant circuits and the transfer function $H_e(s)$ of the boost and buck-boost converters, are worked in section 8.3.

10. Measurement of transfer functions and impedances using a network analyzer is discussed in section 8.4. Careful attention to ground connections is important when measuring small impedances.